Jogos

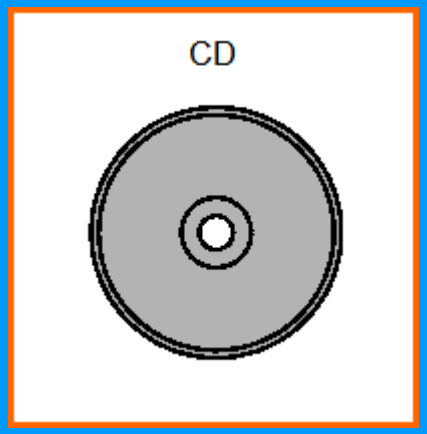

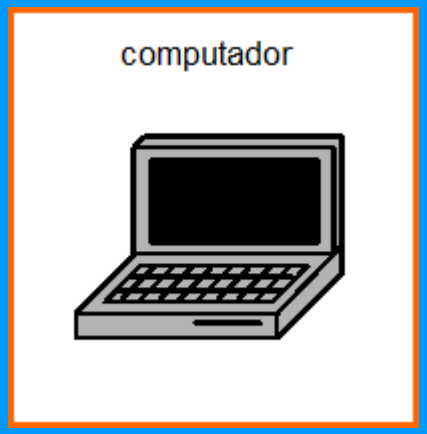

Qual é o número um?

1

1

3

3

4

4

5

5

2

2

número um

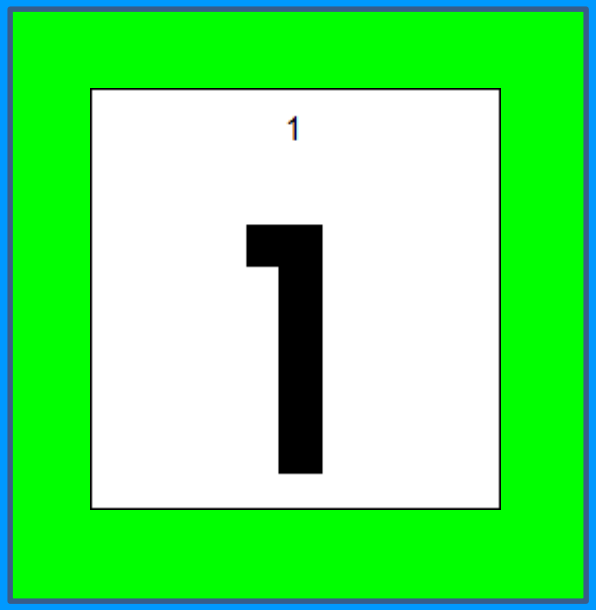

Qual é o número cinco?

1

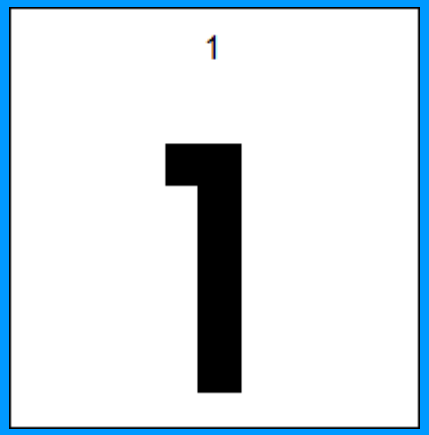

3

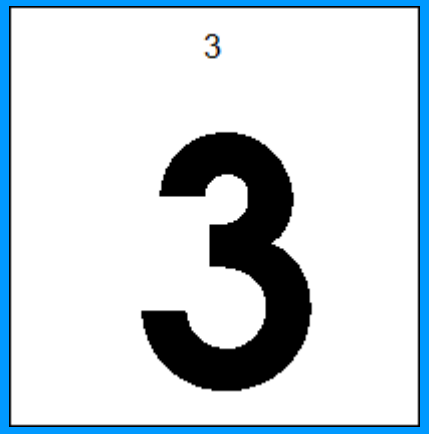

4

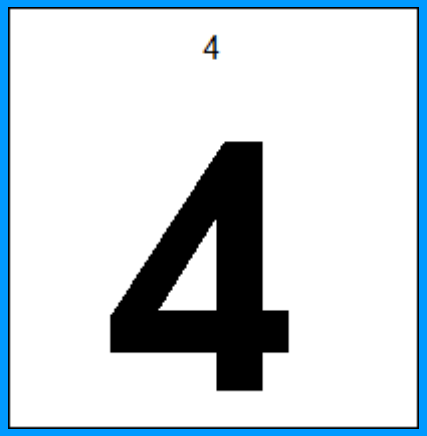

5

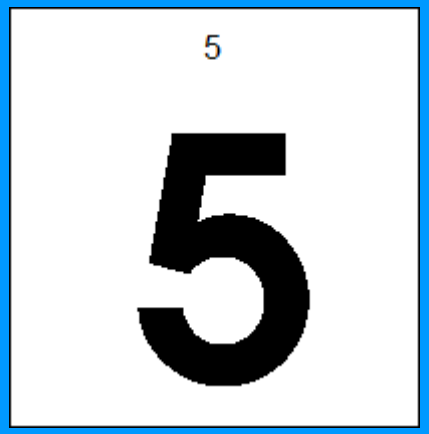

2

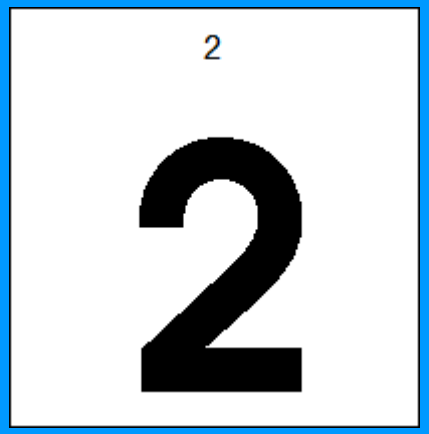

número cinco

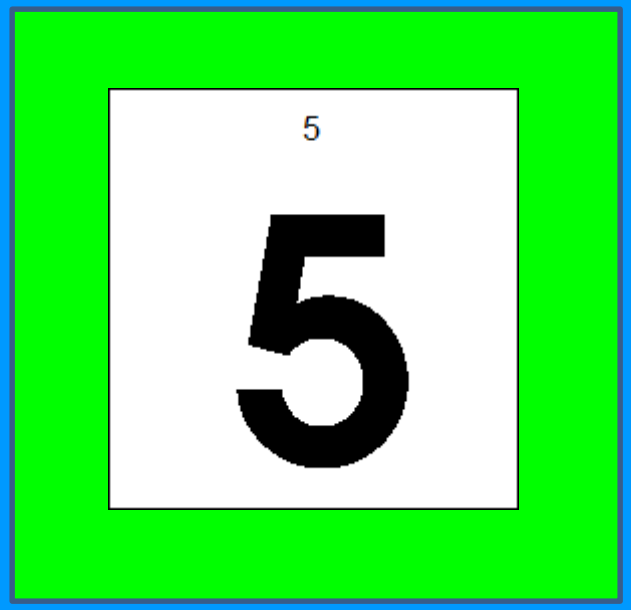

Qual é o número três?

1

1

3

3

4

4

5

5

2

2

número três

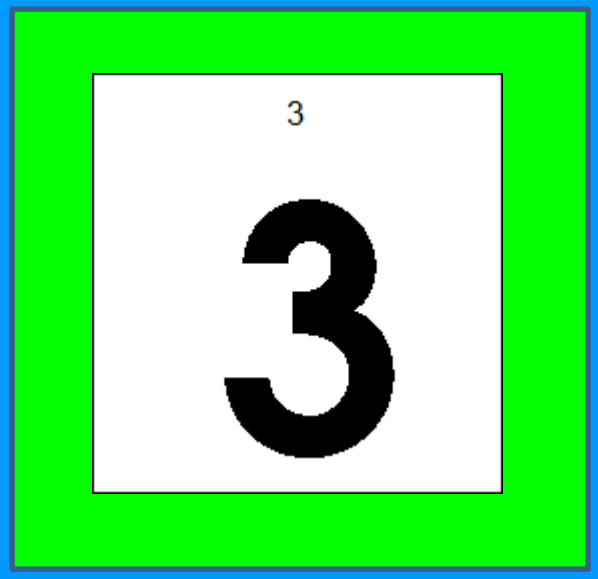

Qual é o número dois?

1

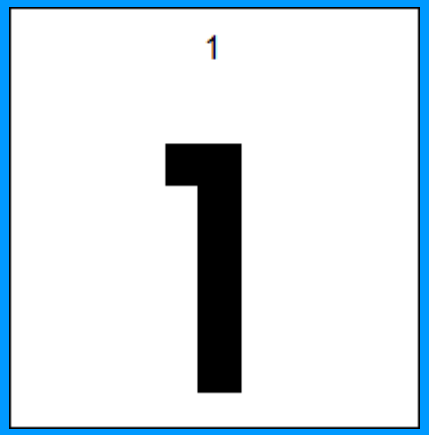

3

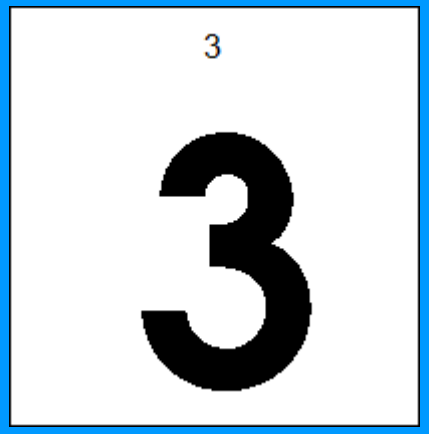

4

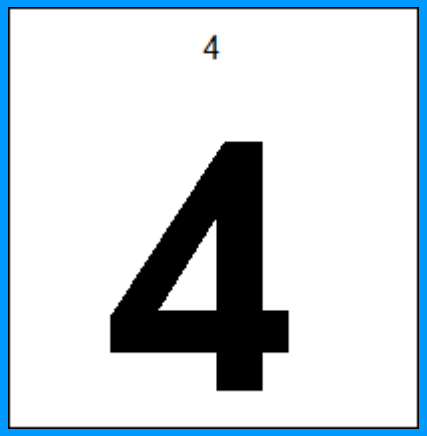

5

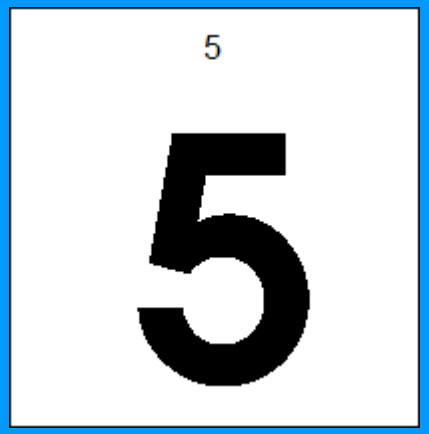

2

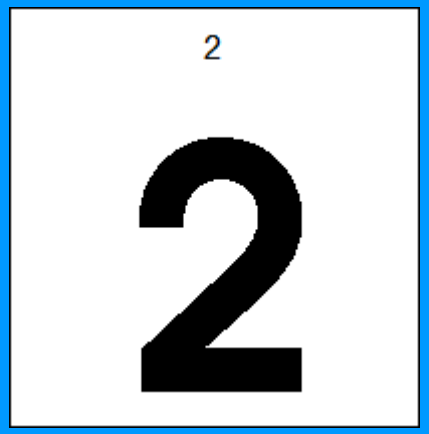

número dois

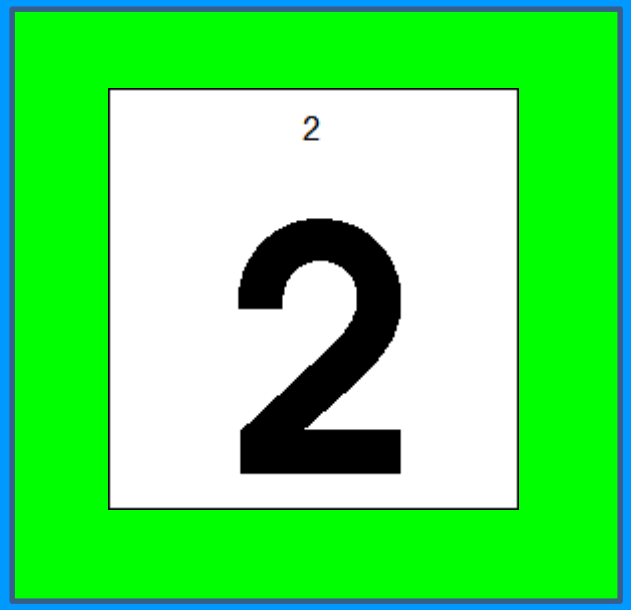

Qual é o número quatro?

1

1

3

3

4

4

5

5

2

2

número quatro

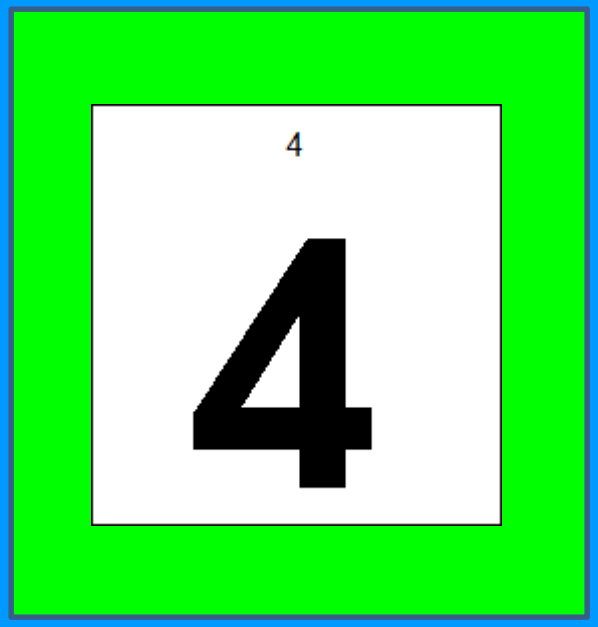

Conta as tabletes de chocolate

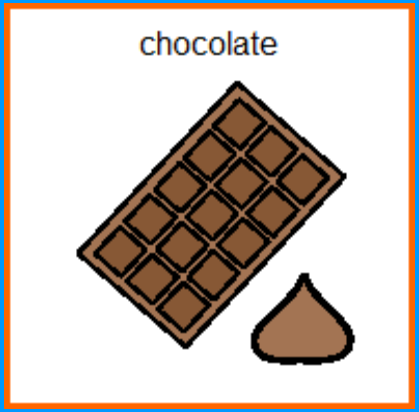

chocolate

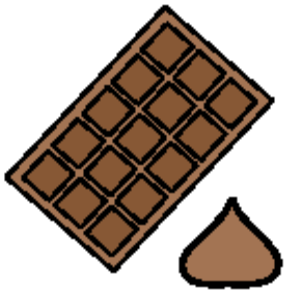

1

1

Conta as chávenas

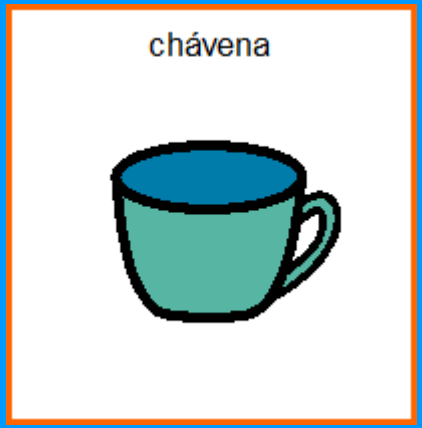

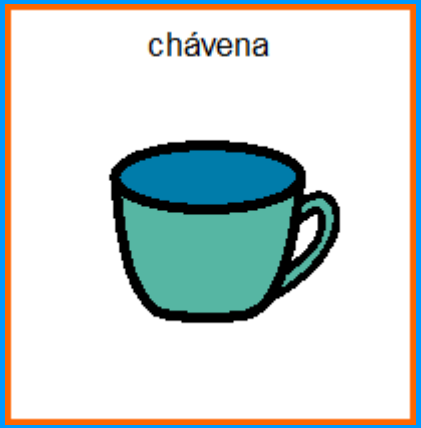

chávena

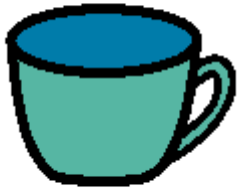

chávena

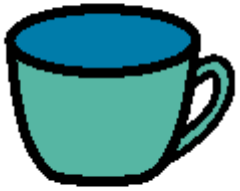

2

2

Conta as colheres

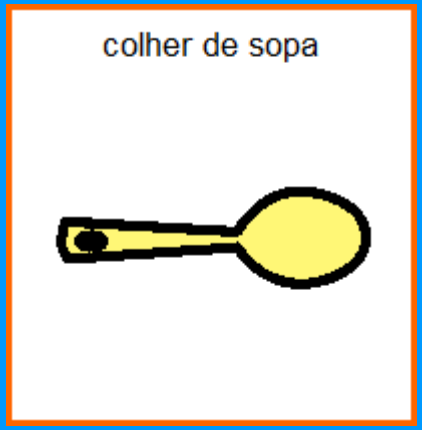

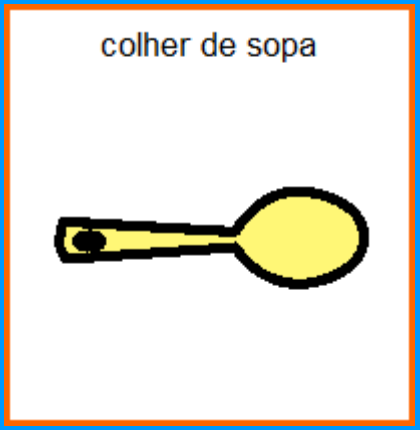

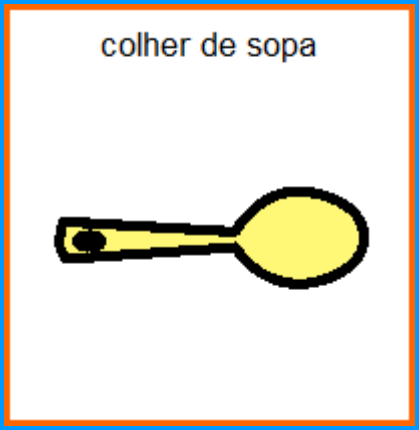

colher de sopa

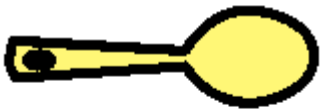

colher de sopa

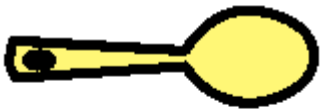

colher de sopa

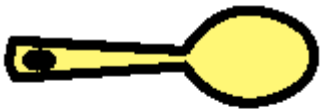

3

3

Conta os limões

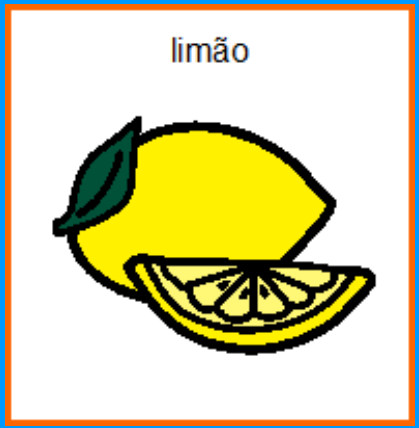

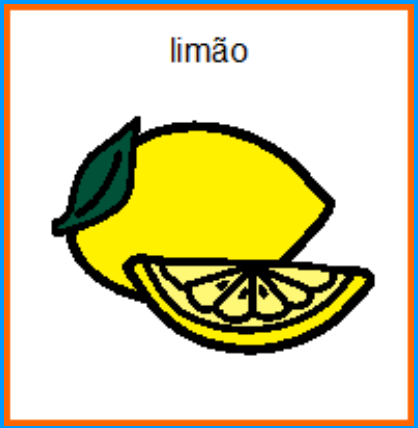

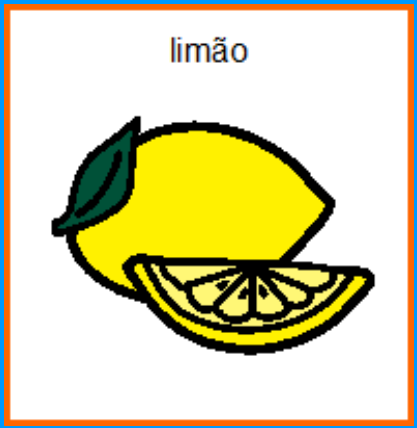

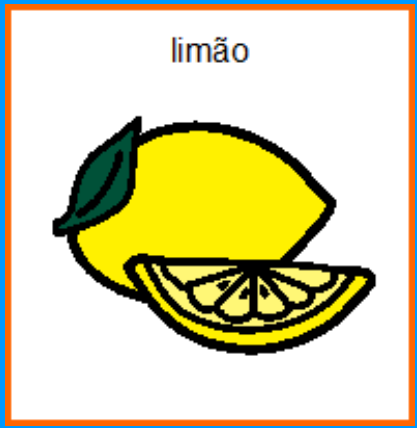

limão

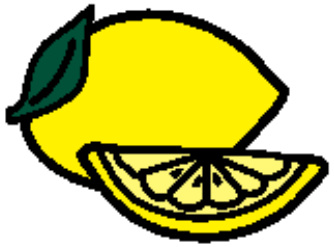

limão

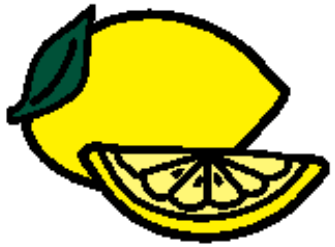

limão

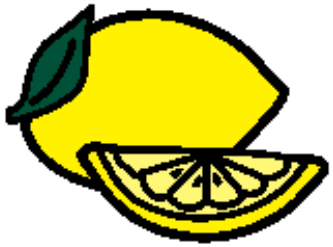

limão

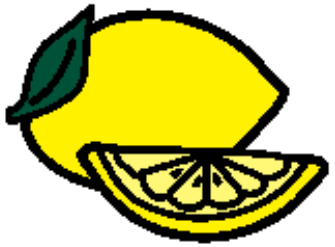

4

4

Conta os ovos

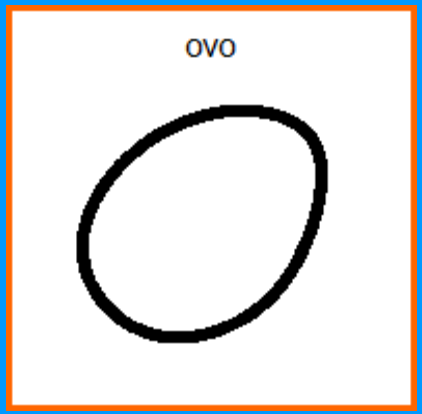

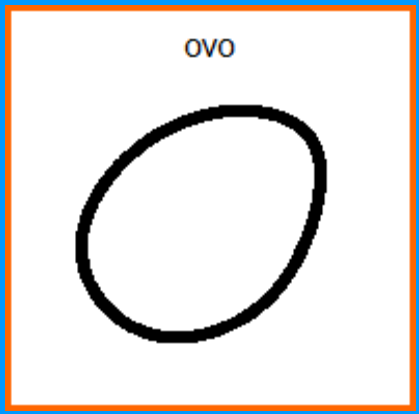

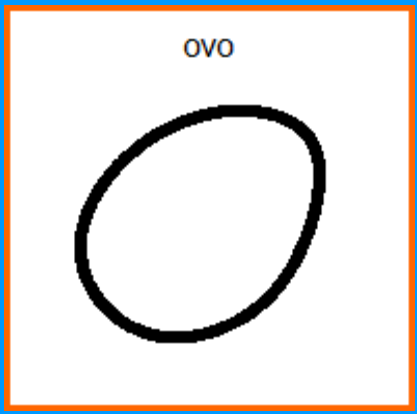

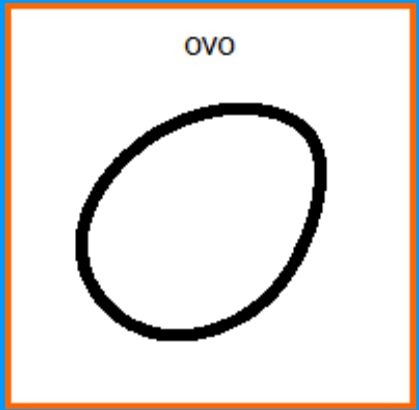

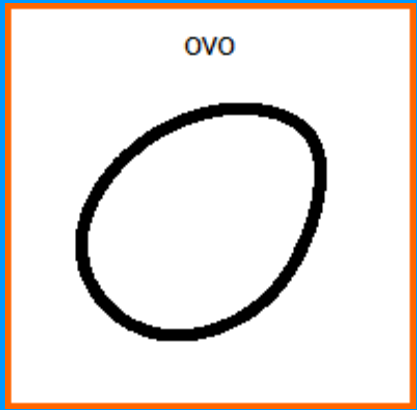

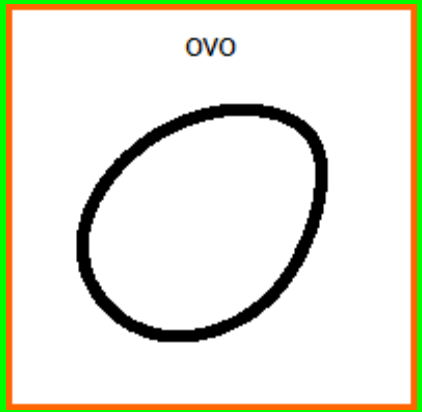
OVO

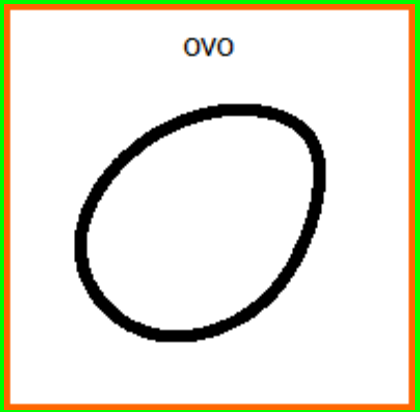
OVO

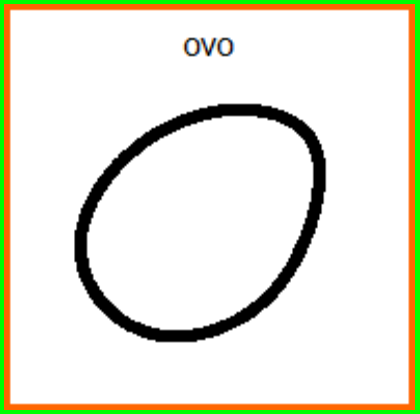
OVO

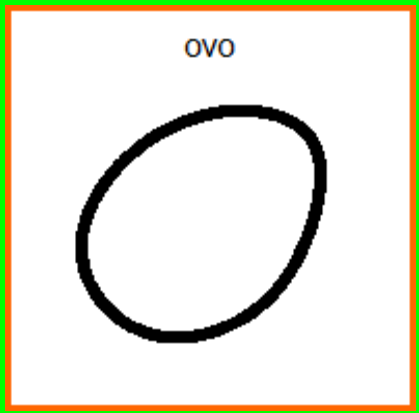
OVO

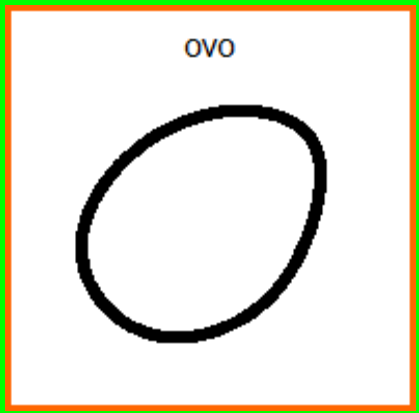
OVO

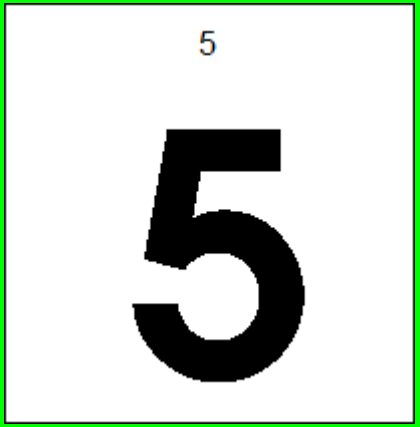
5
5

Conta as chávenas

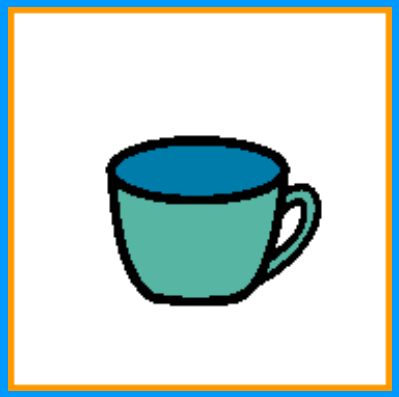

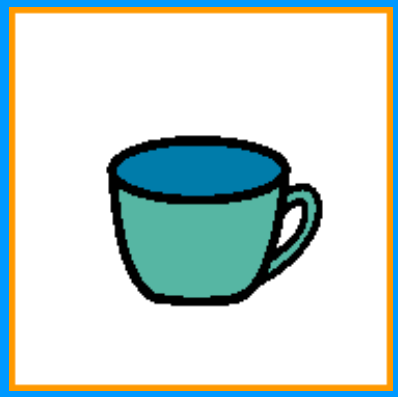

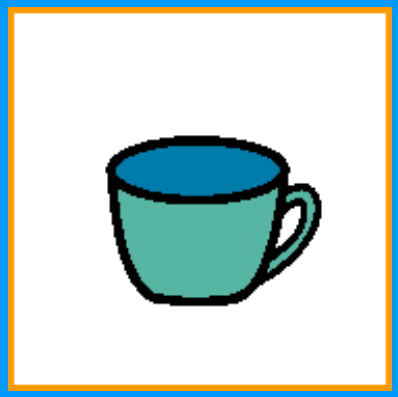

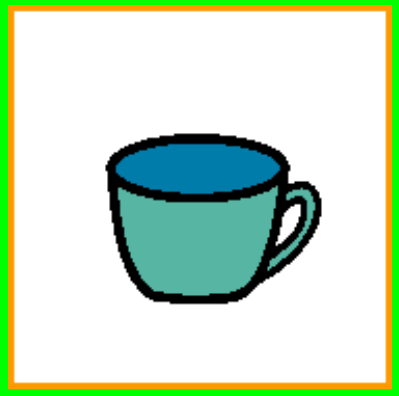

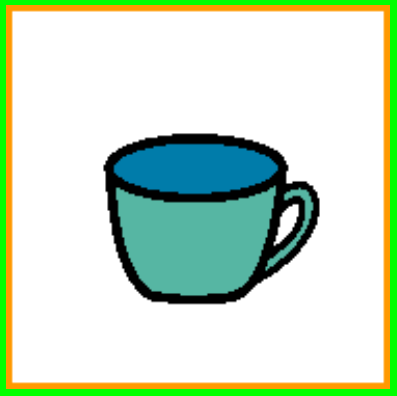

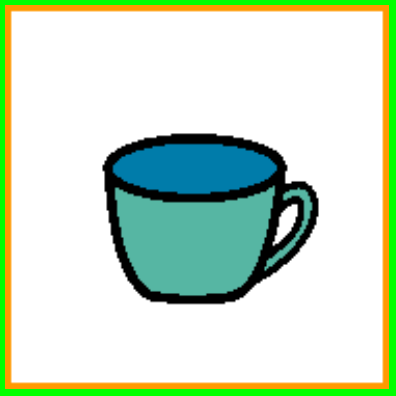

3

3

Conta as tigelas

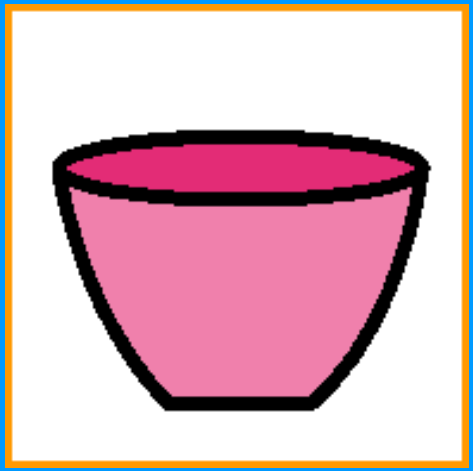

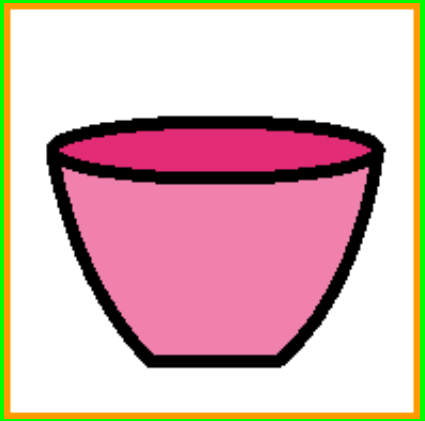

1

1

Conta as colheres de pau

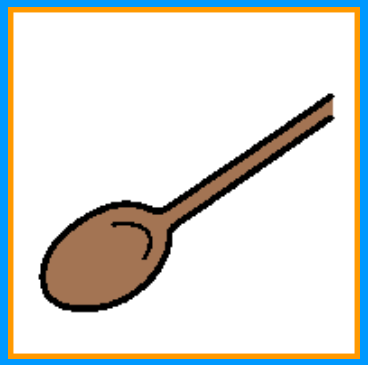
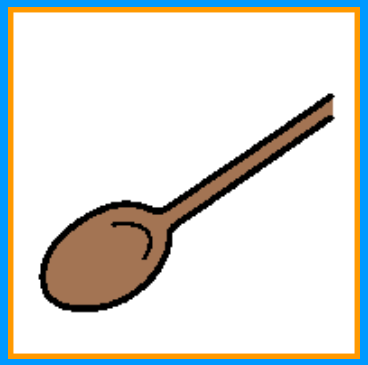
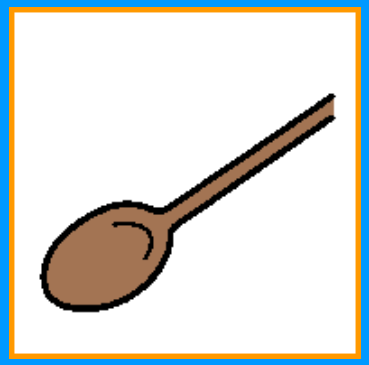
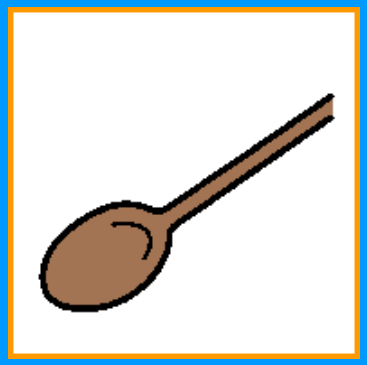
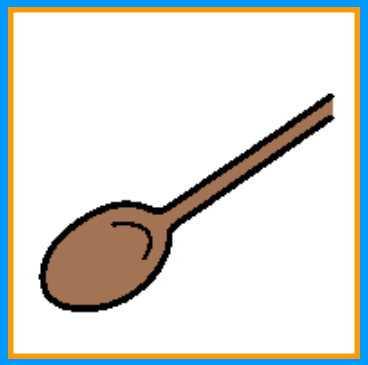

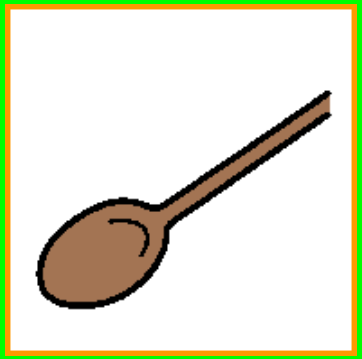
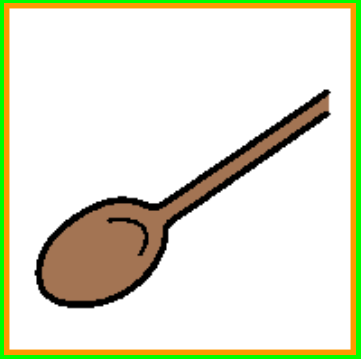
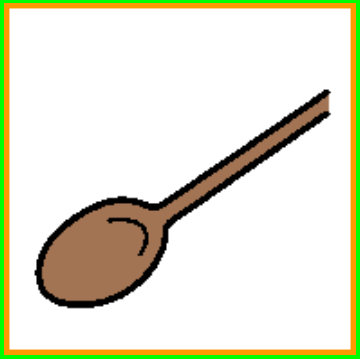
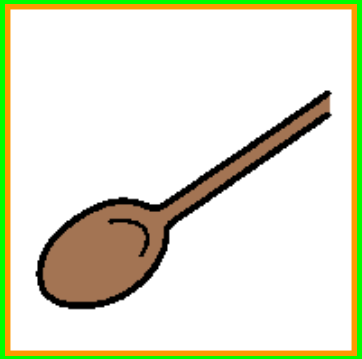
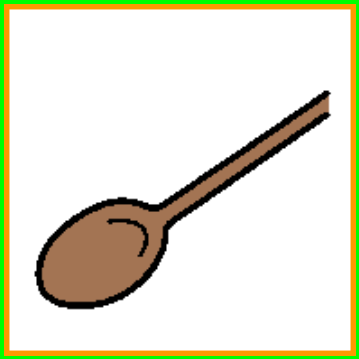

5

5

Conta as facas

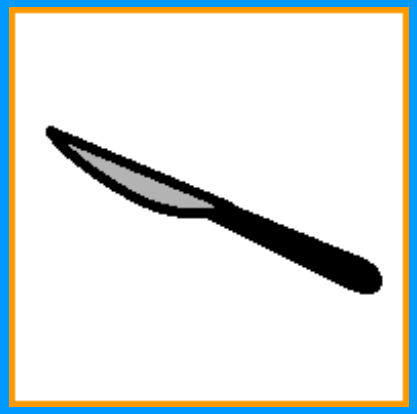

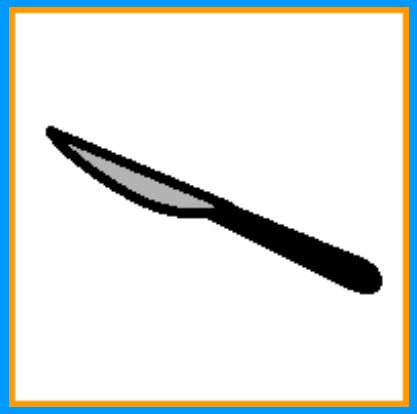

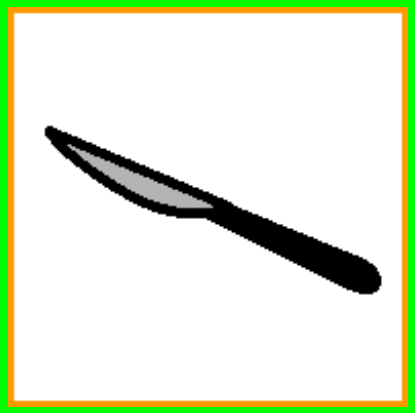

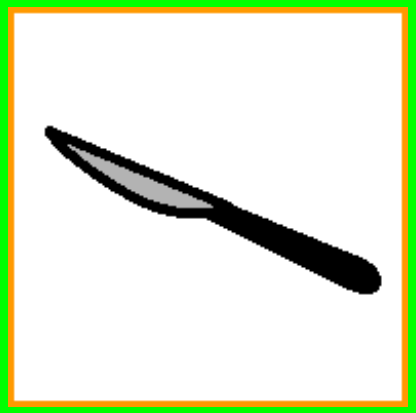

2

2

Conta as formas

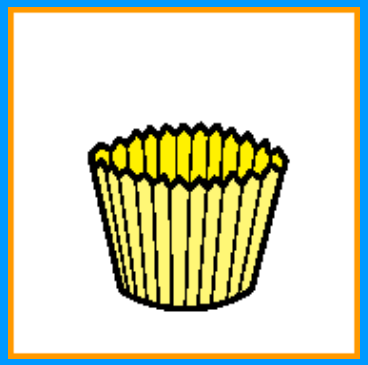
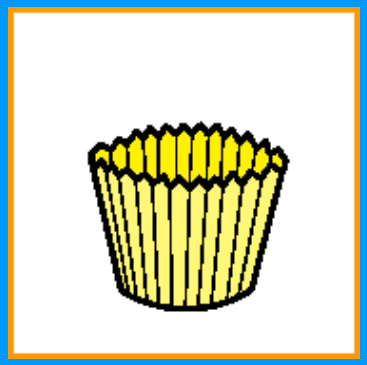
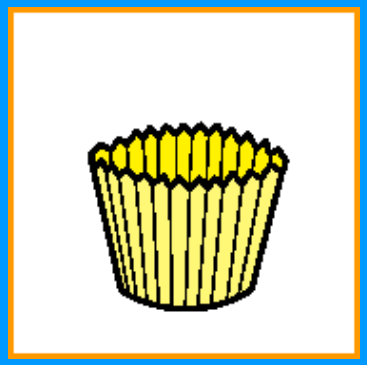
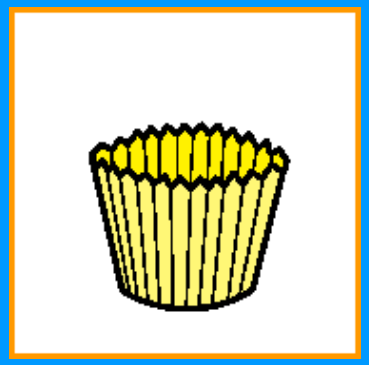

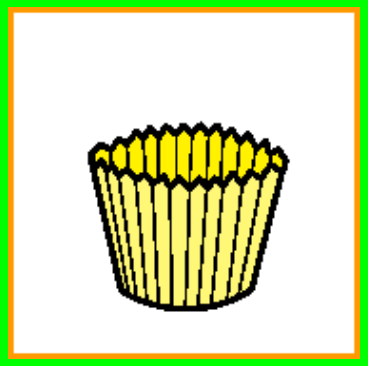
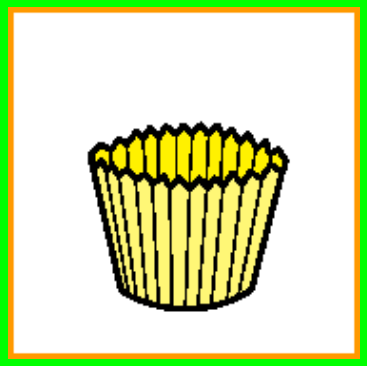
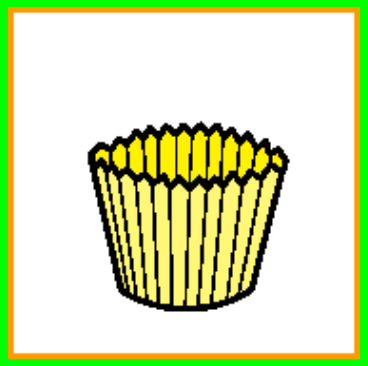
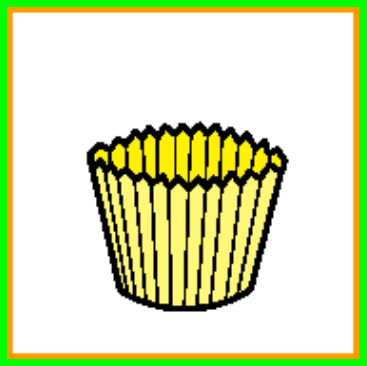

4

4

Vamos contar do 1 ao 5

5

5

3

3

1

1

2

2

4

4

Vamos contar do 1 ao 5

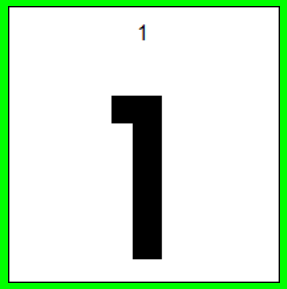

Vamos contar do 1 ao 5

5

5

3

3

1

1

2

2

4

4

Vamos contar do 1 ao 5

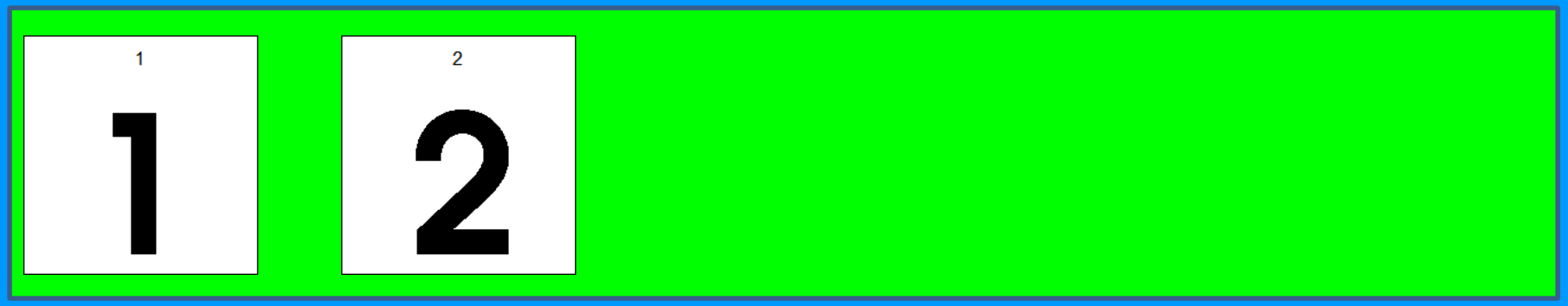

Vamos contar do 1 ao 5

5

5

3

3

1

1

2

2

4

4

Vamos contar do 1 ao 5

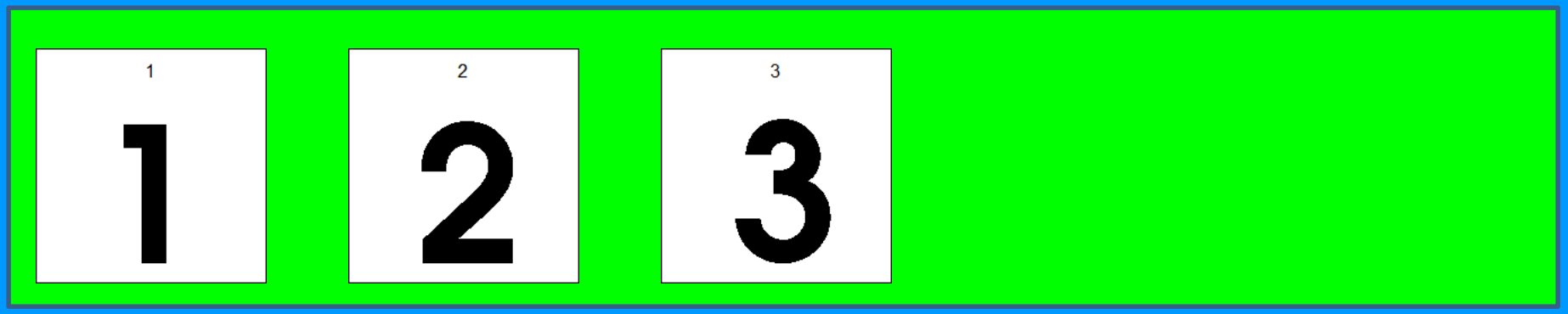

Vamos contar do 1 ao 5

5

5

3

3

1

1

2

2

4

4

Vamos contar do 1 ao 5

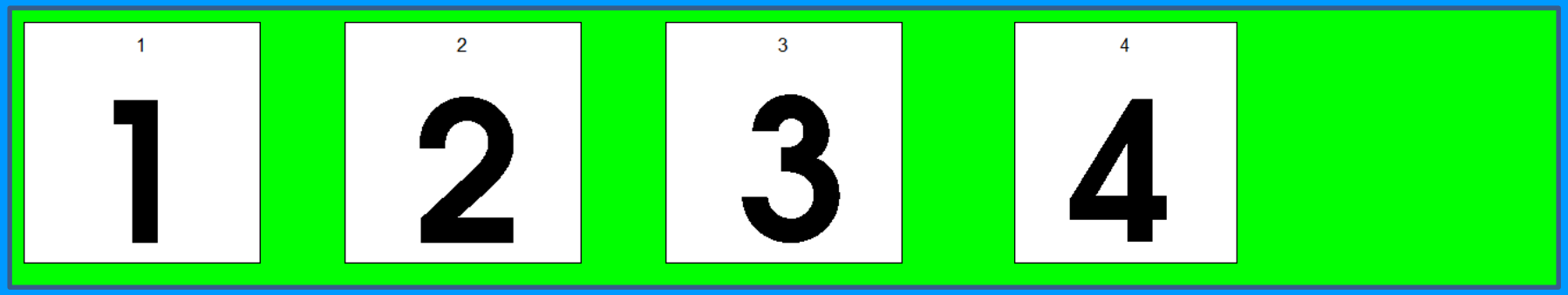

Vamos contar do 1 ao 5

5

5

3

3

1

1

2

2

4

4

Vamos contar do 1 ao 5

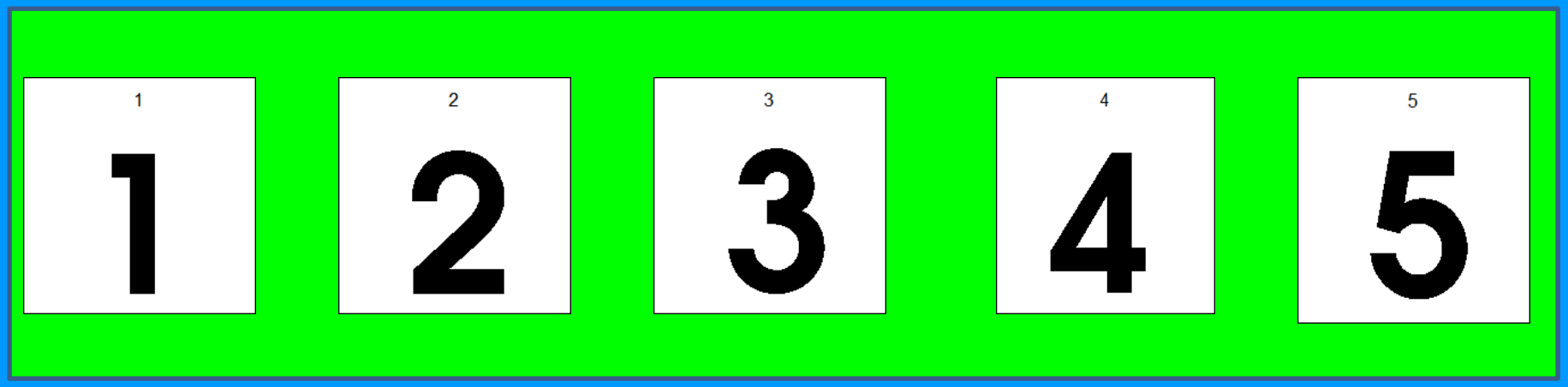

Qual a caixa que tem 3 ovos?

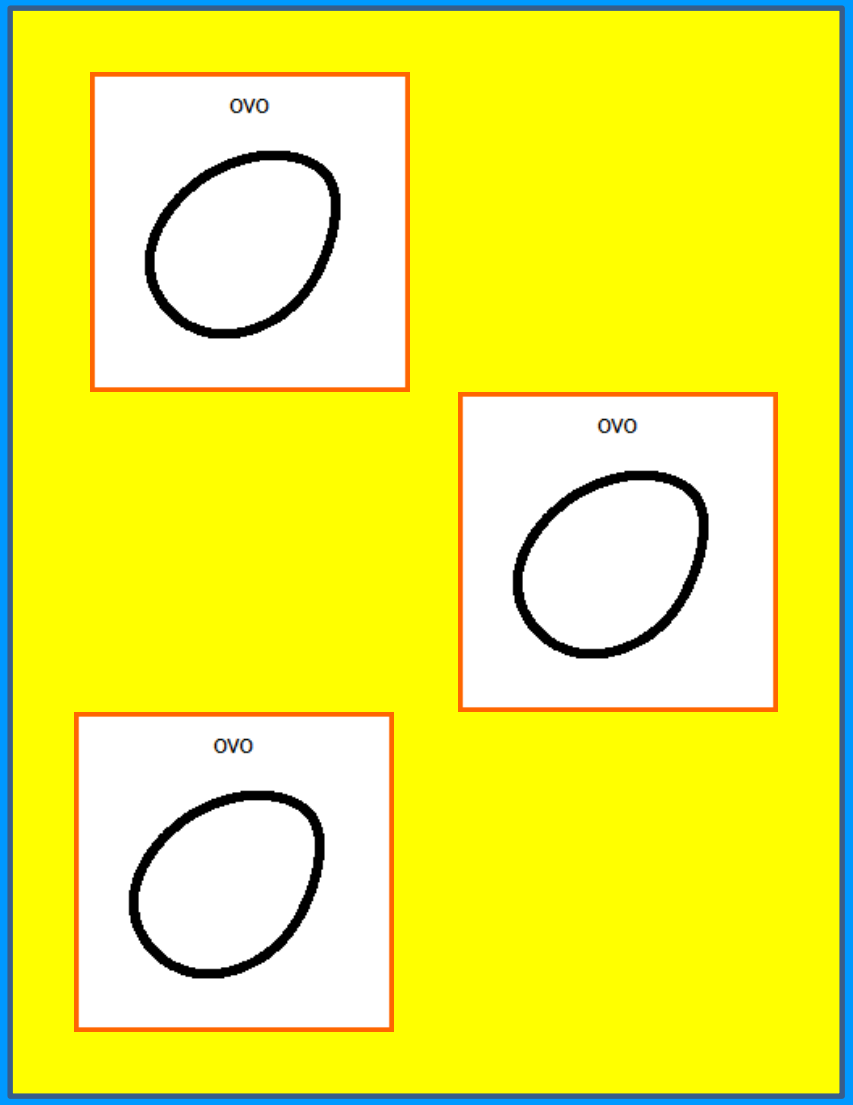

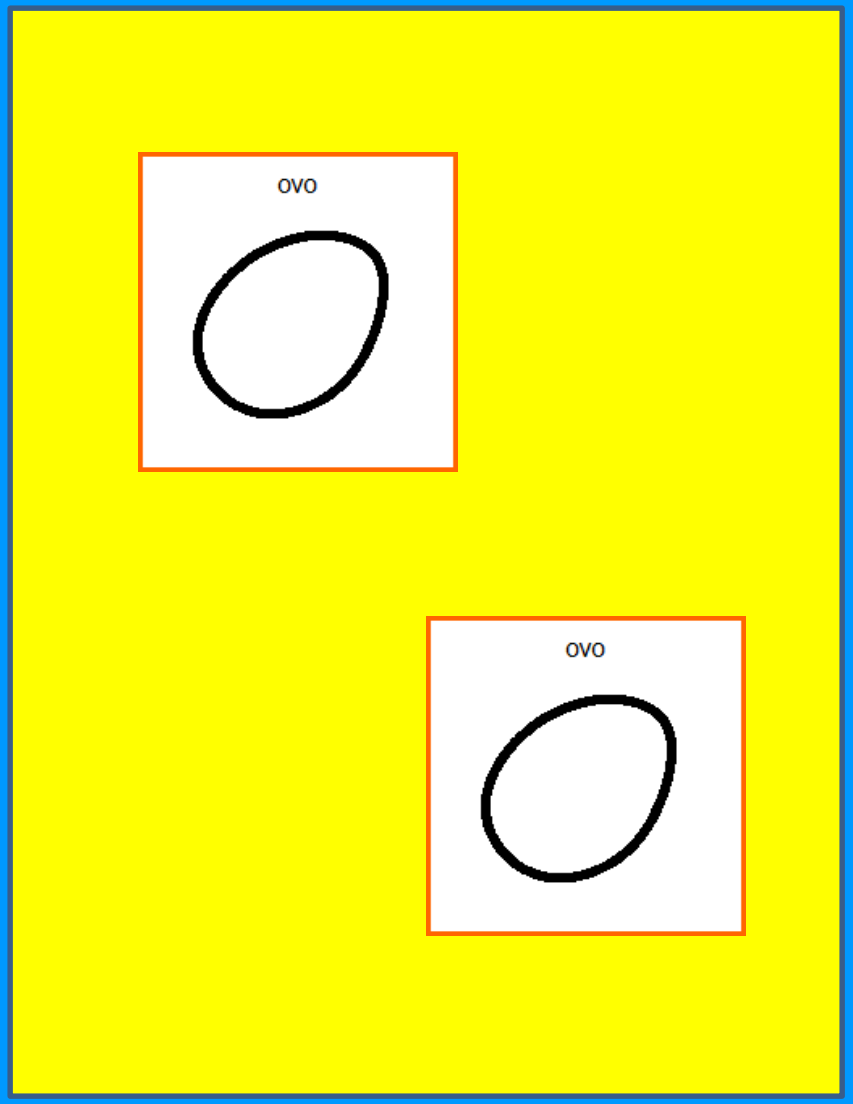

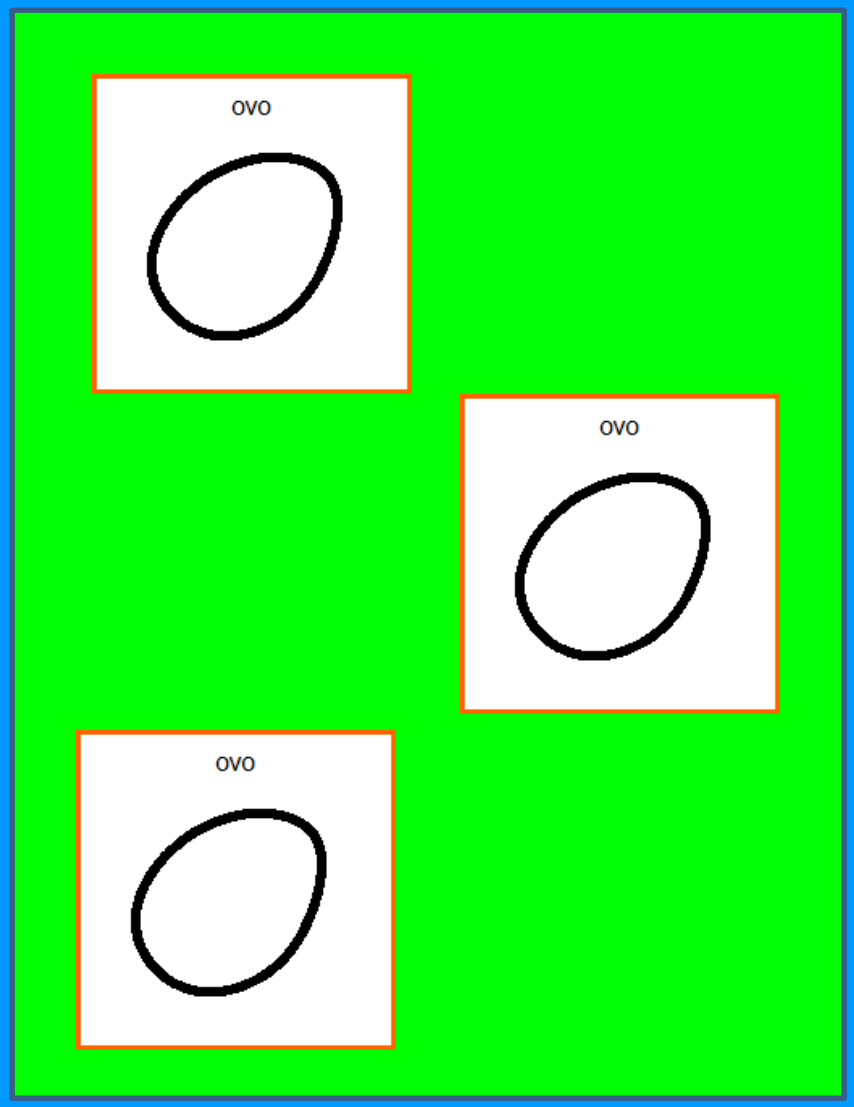
ovo
ovo
ovo

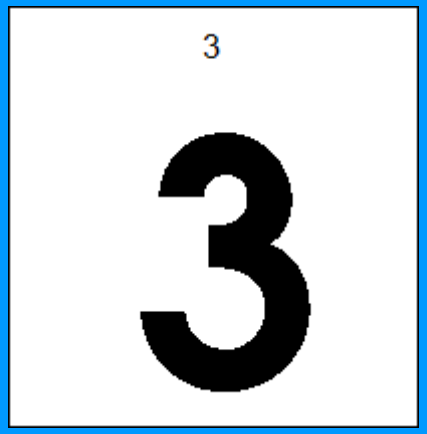
3
3

Qual a caixa que tem 1 ovo?

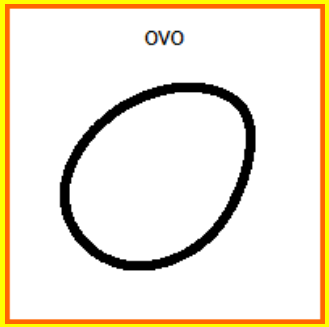

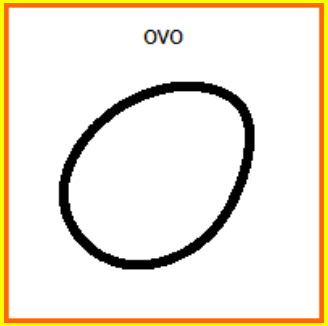

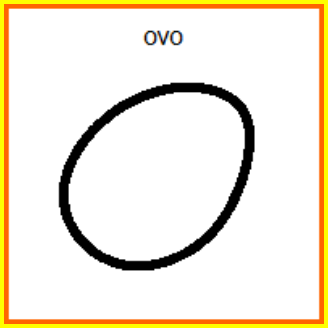

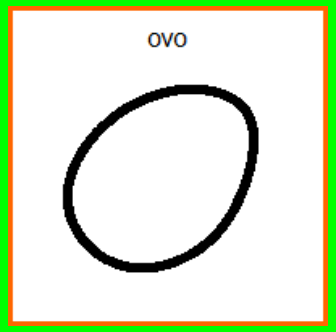
ovo

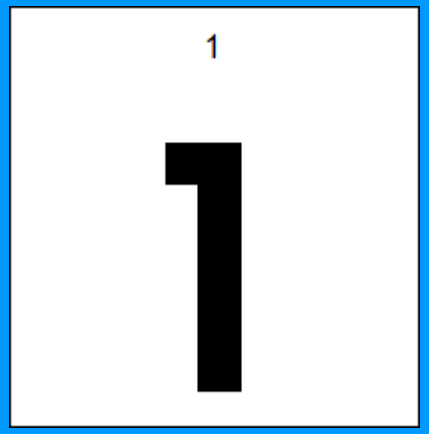
1

Qual a caixa que tem 5 ovos?

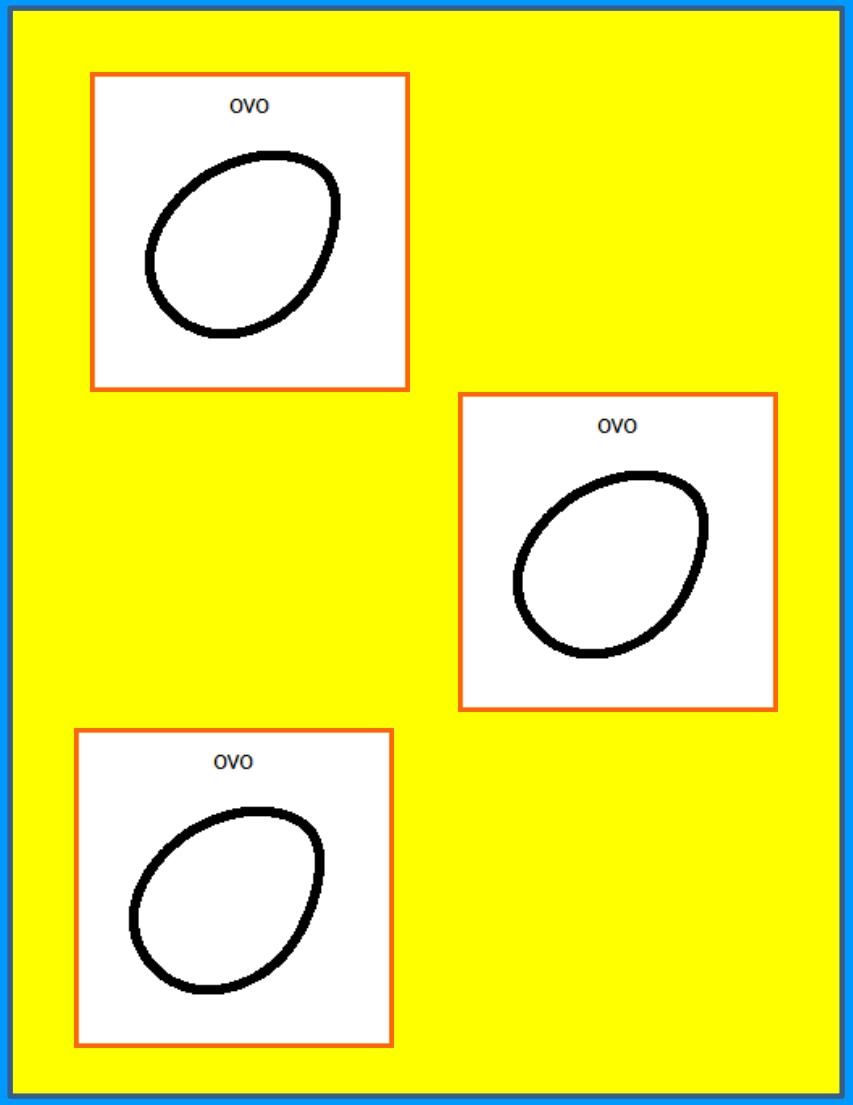

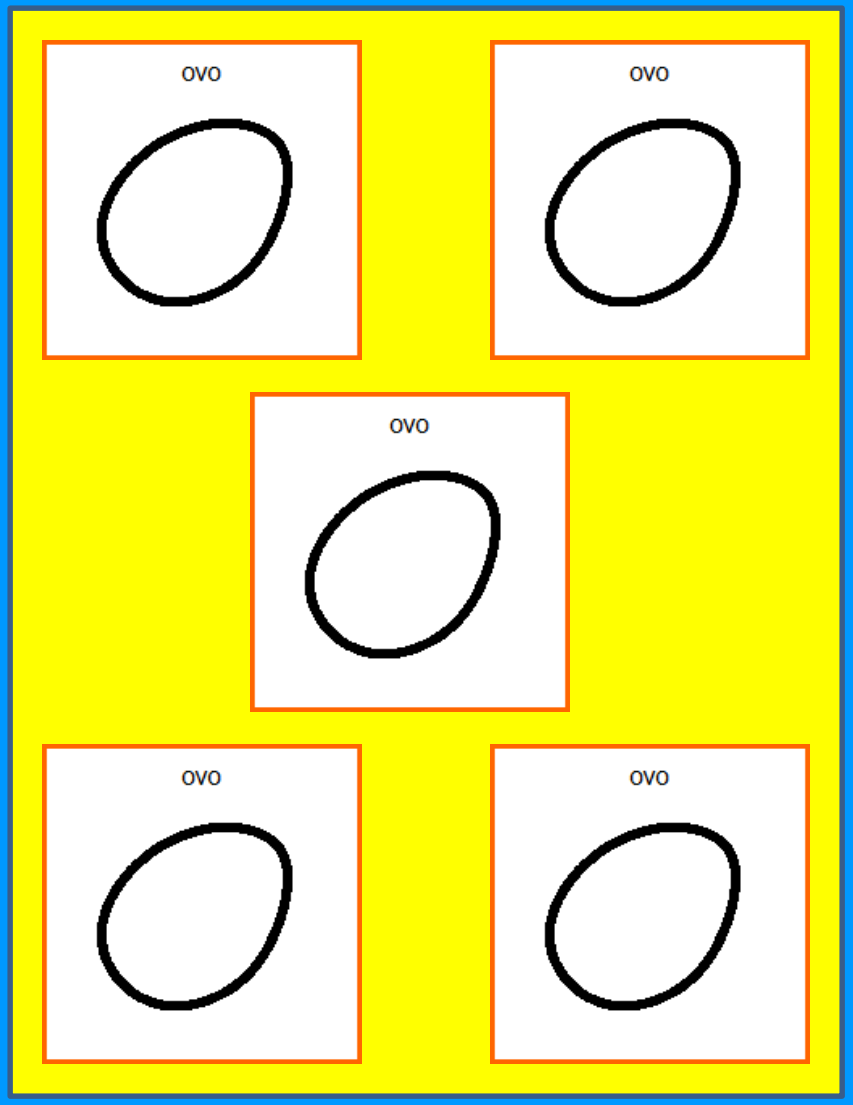

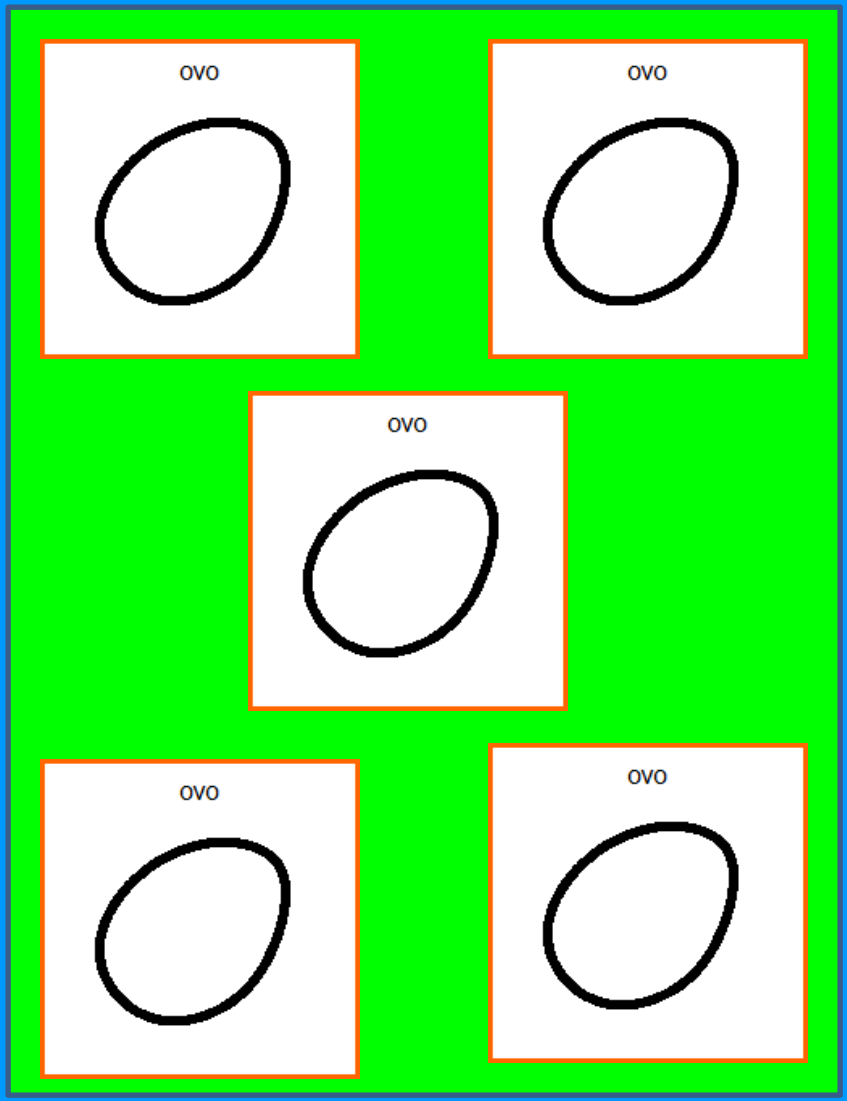

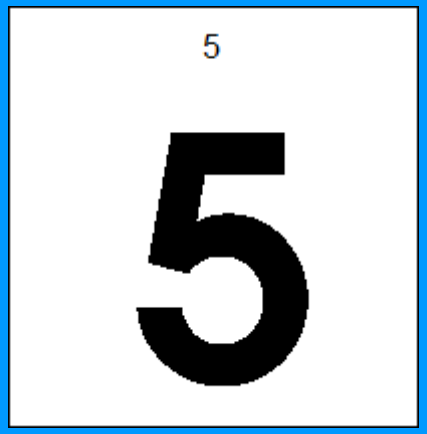

ovo
ovo
ovo
ovo
ovo

5
5

Qual a caixa que tem 4 ovos?

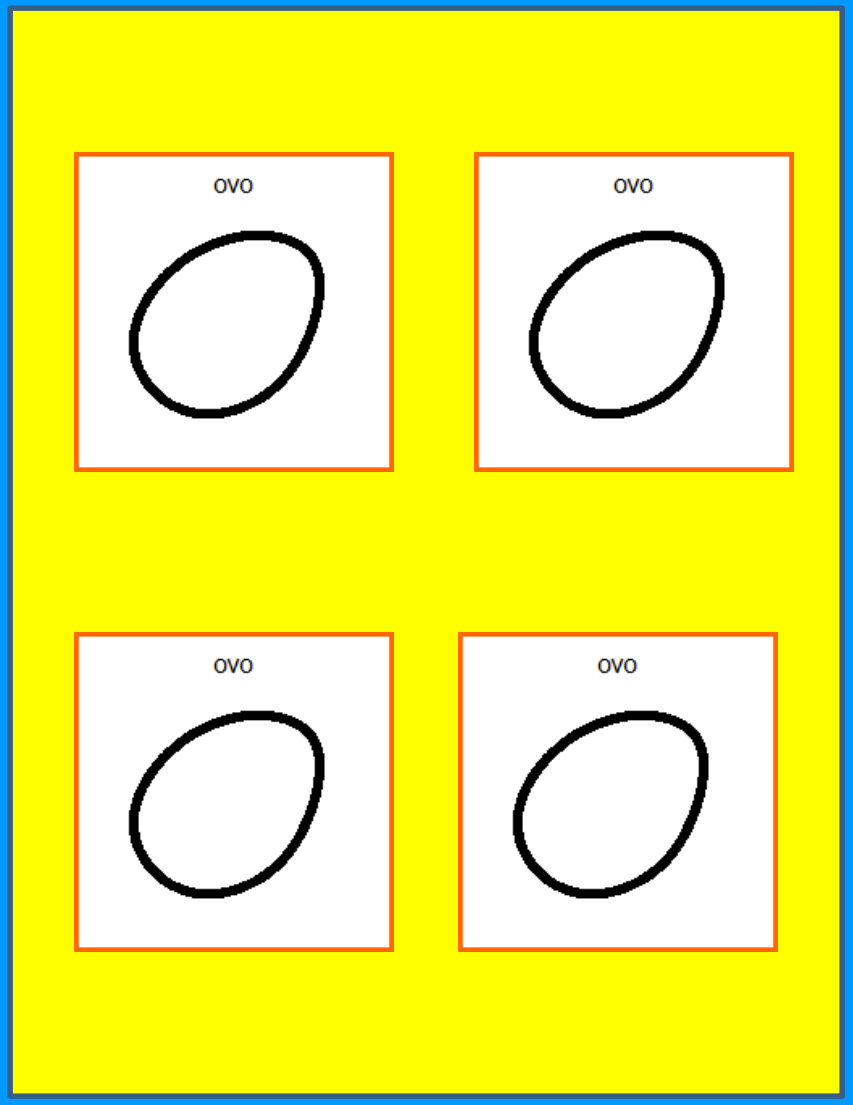

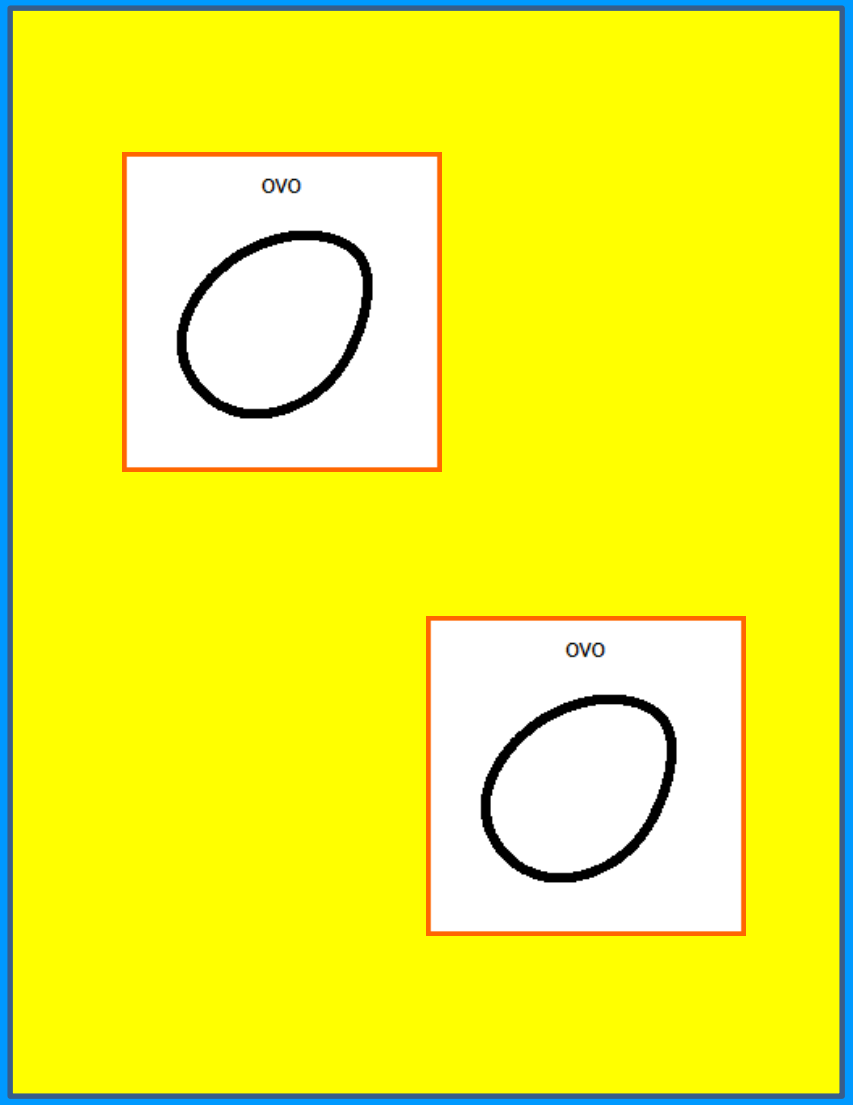

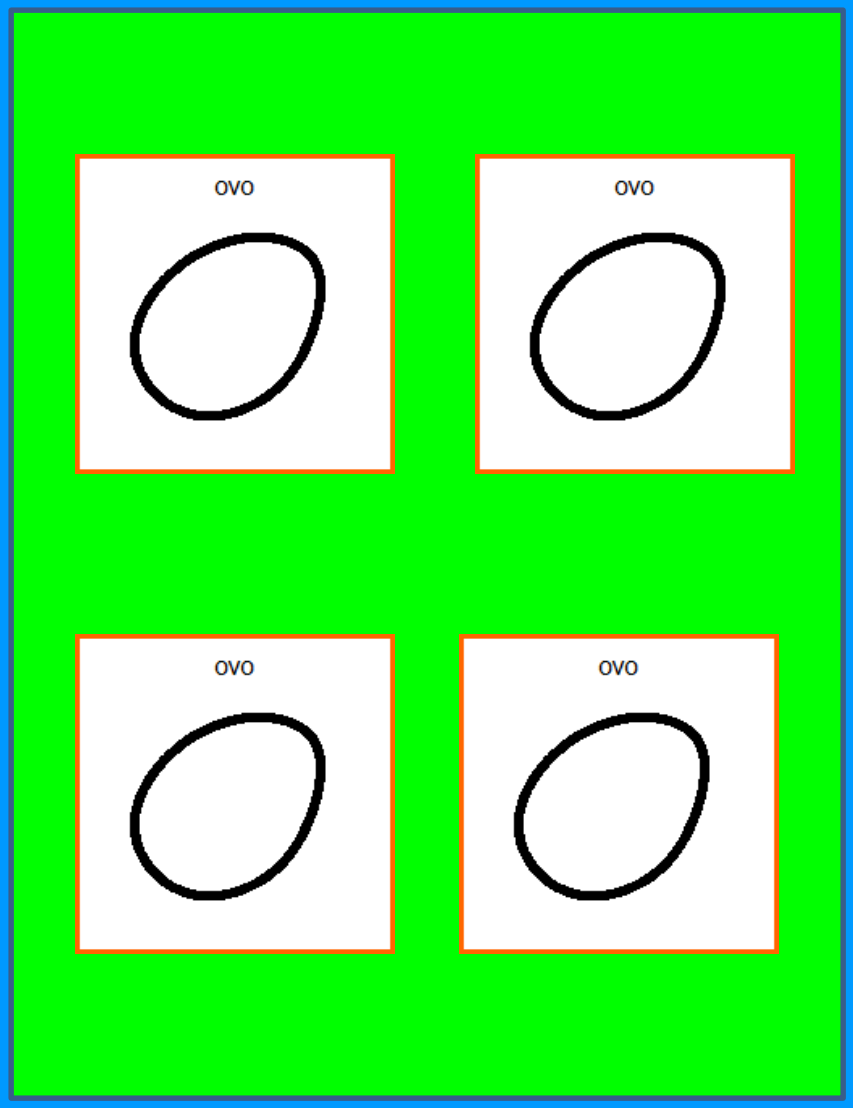
OVO
OVO
OVO
OVO

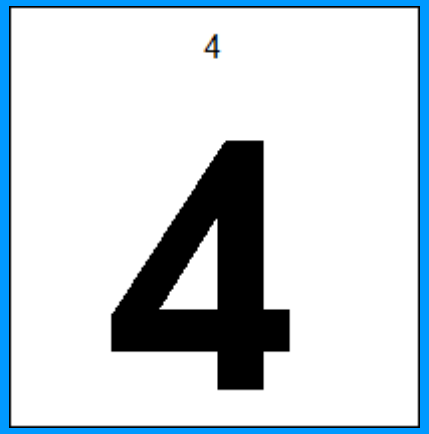
4
4

Qual a caixa que tem mais chávenas?

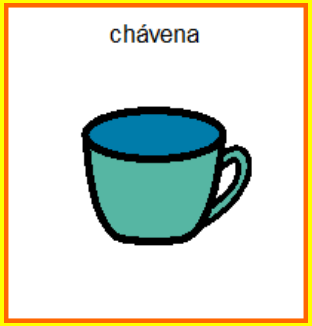

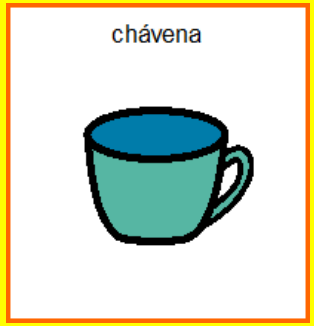

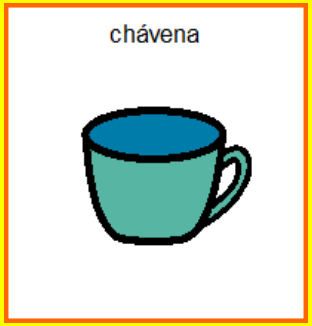

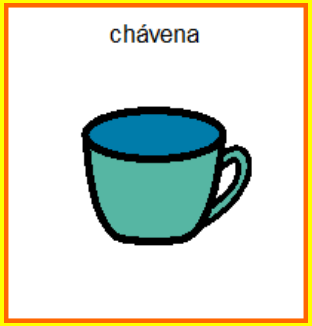

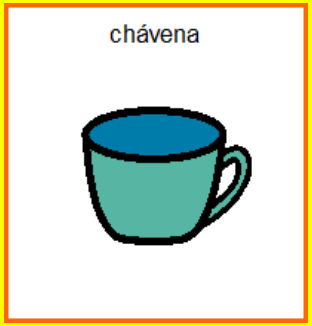

chávena

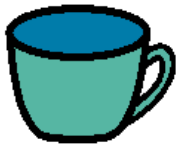

chávena

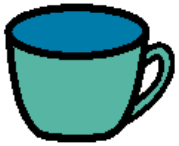

chávena

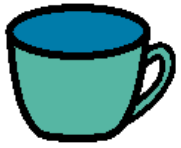

3

3

Qual a caixa que tem menos chávenas?

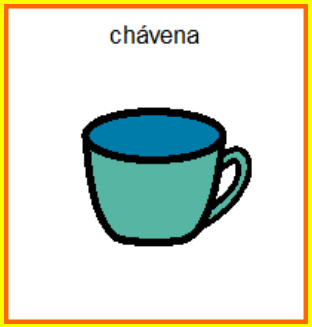

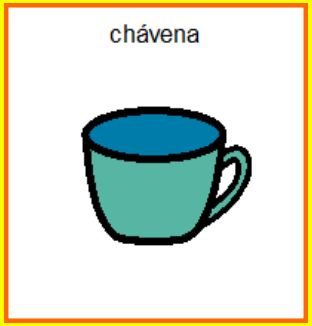

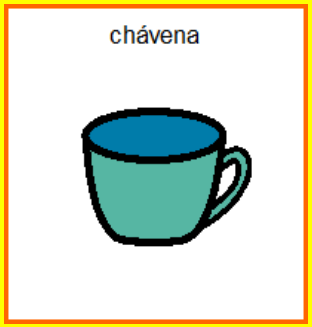

chávena

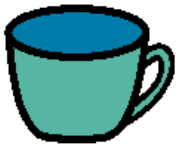

1

1

Qual a caixa que tem mais chávenas?

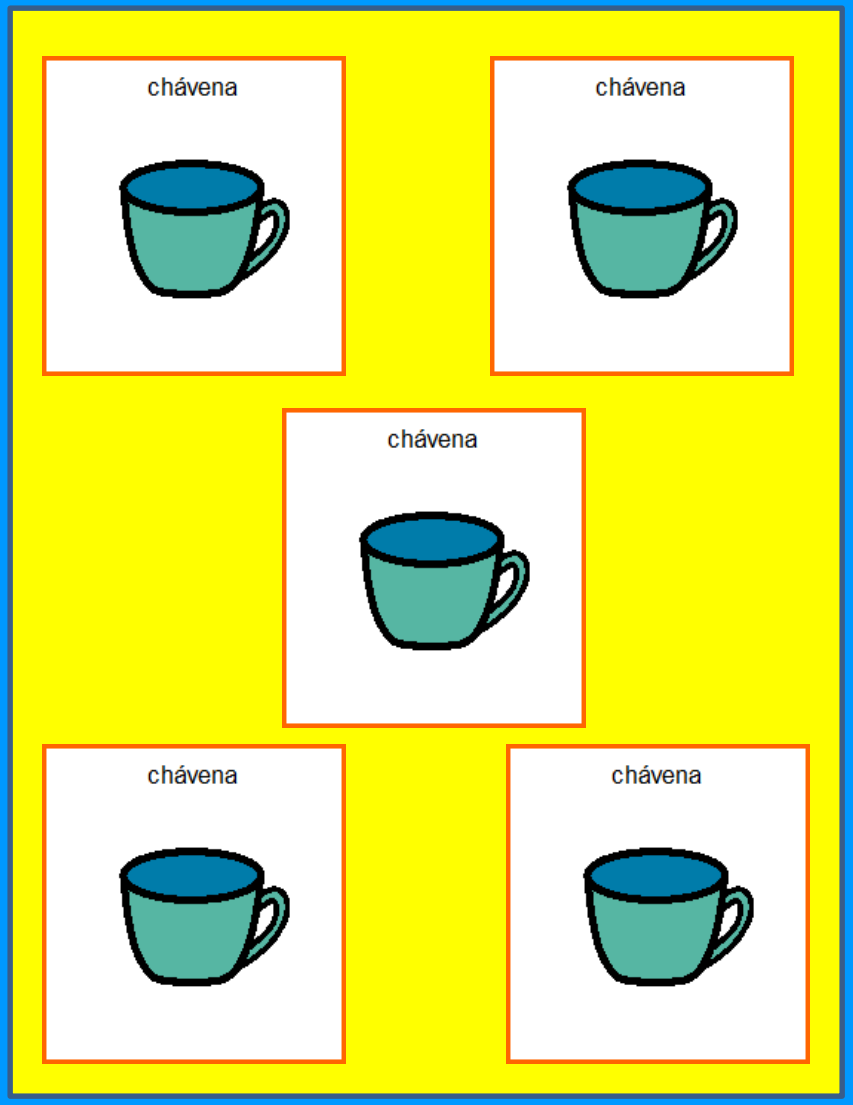

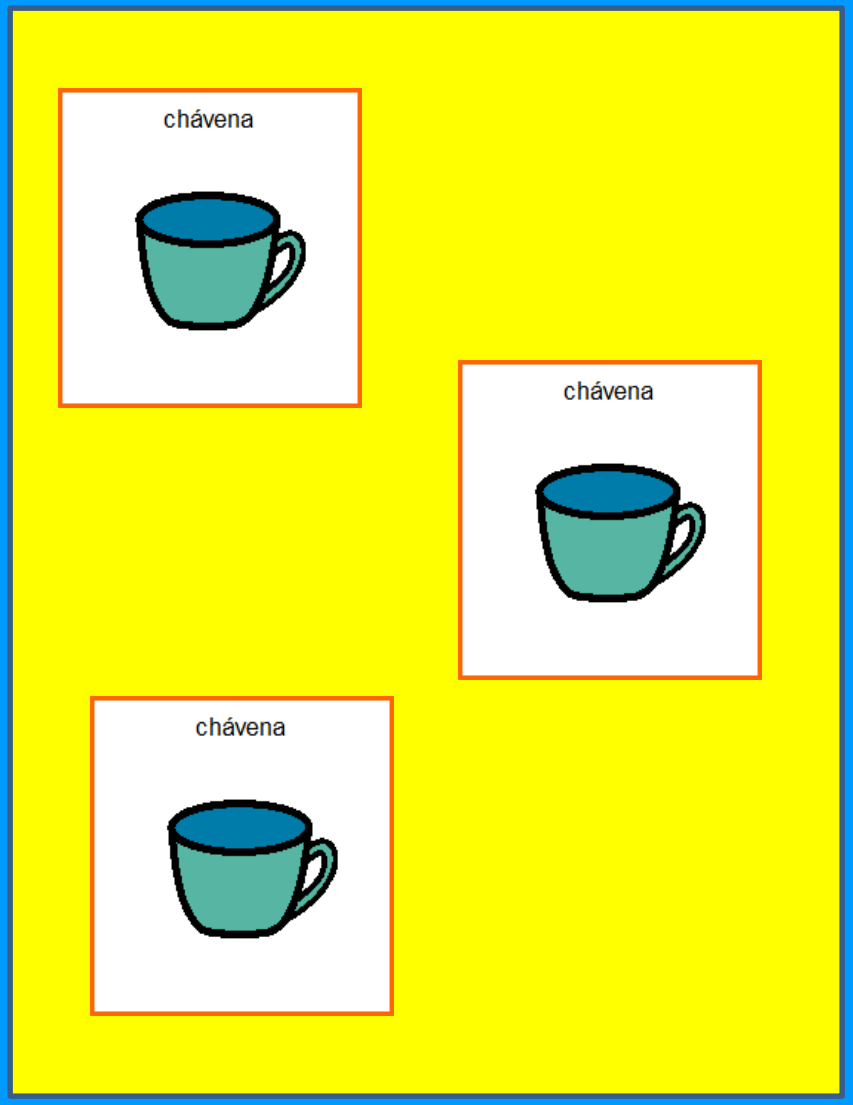

chávena

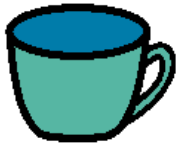

chávena

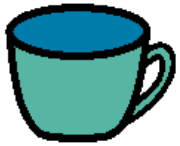

chávena

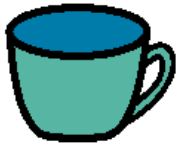

chávena

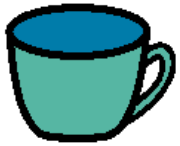

chávena

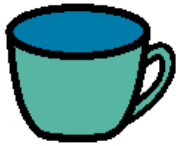

5

5

Qual a caixa que tem menos chávenas?

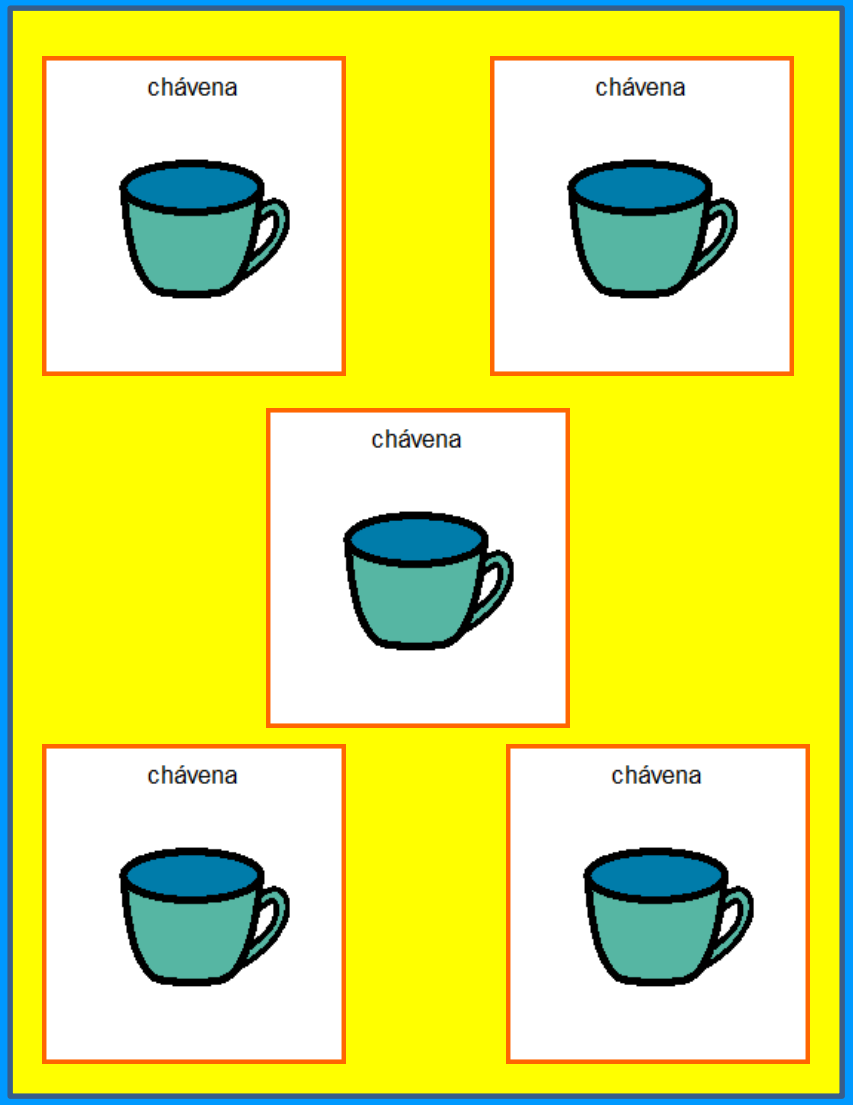

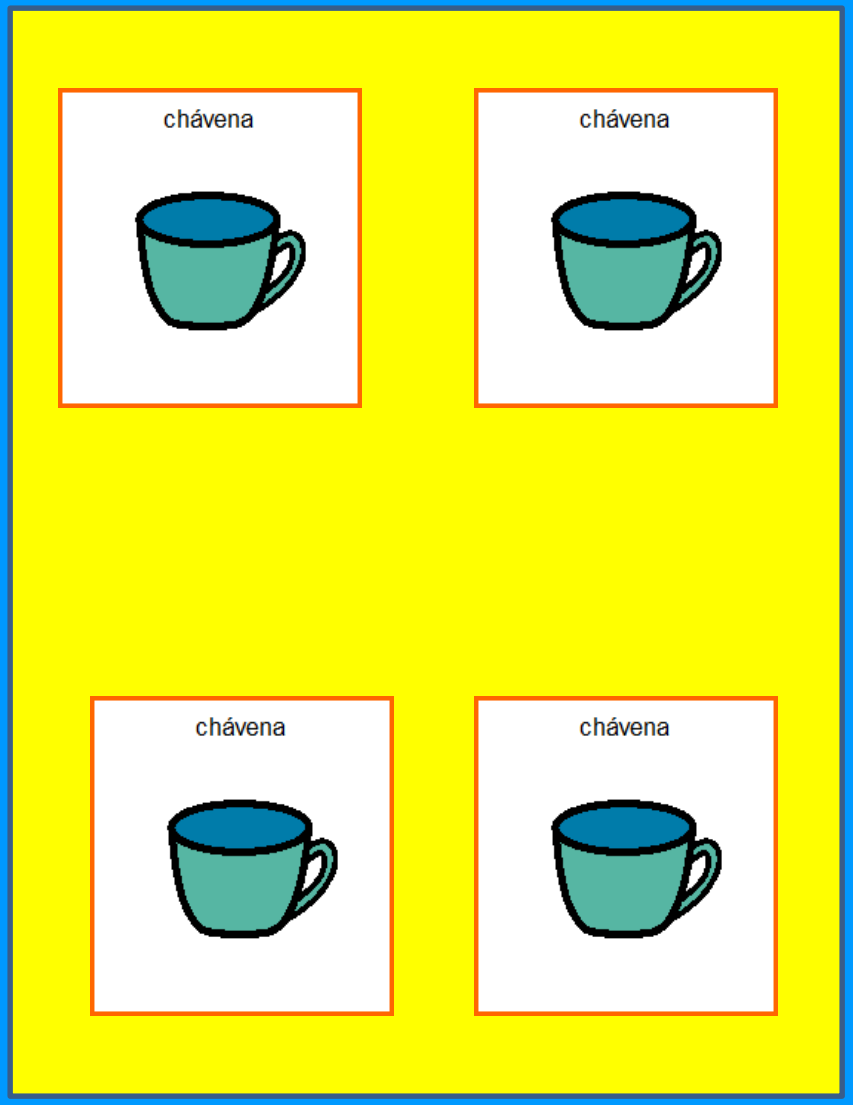

chávena

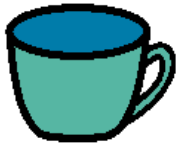

chávena

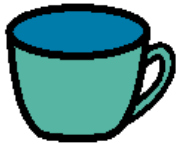

chávena

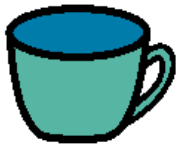

chávena

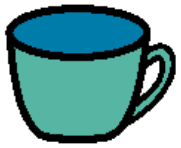

4

4

Qual a caixa que tem mais chávenas?

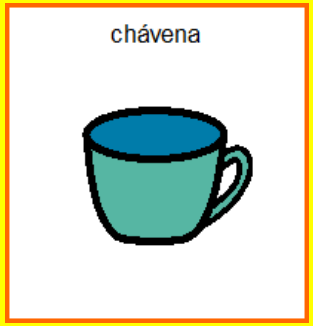

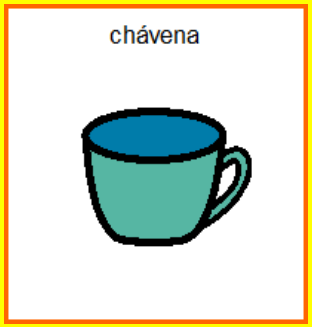

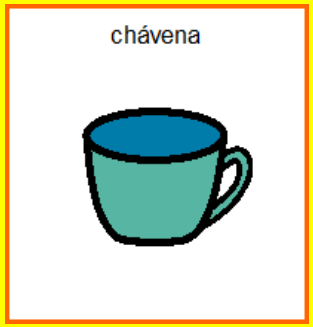

chávena

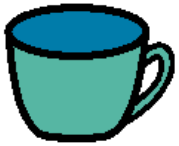

chávena

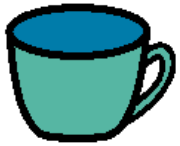

2

2

Onde está o símbolo igual?

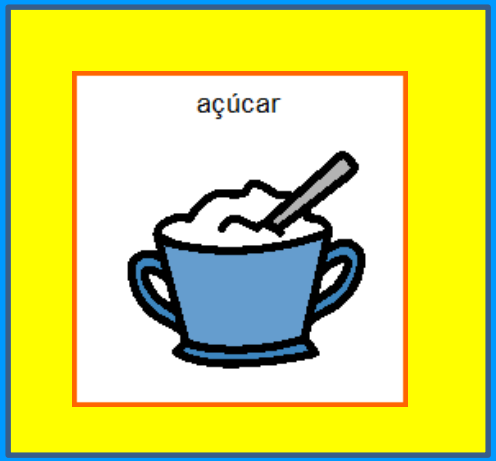

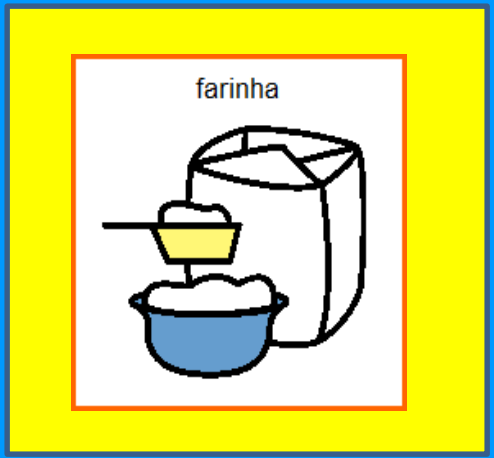

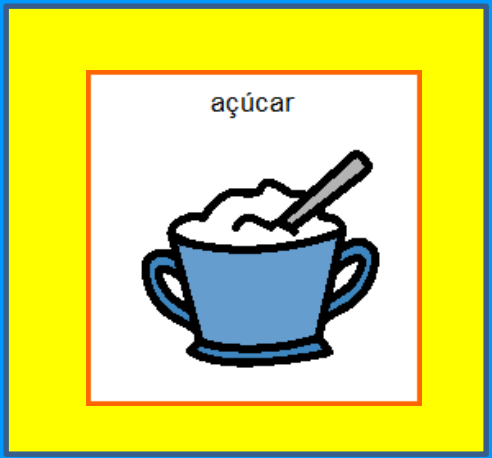

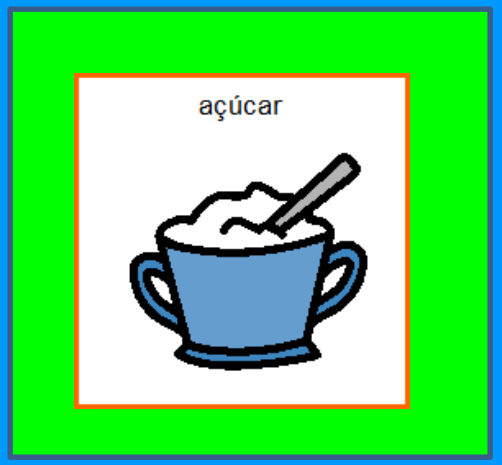

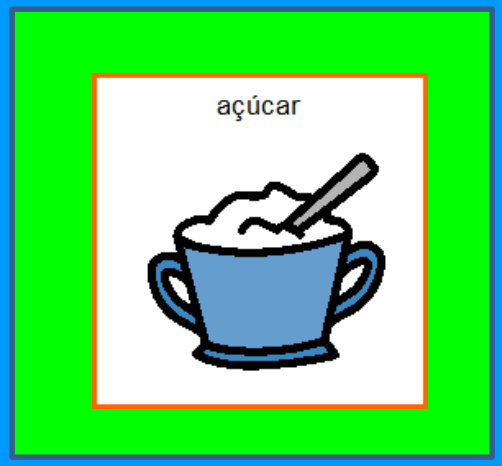

açúcar

=

açúcar

Onde está o símbolo igual?

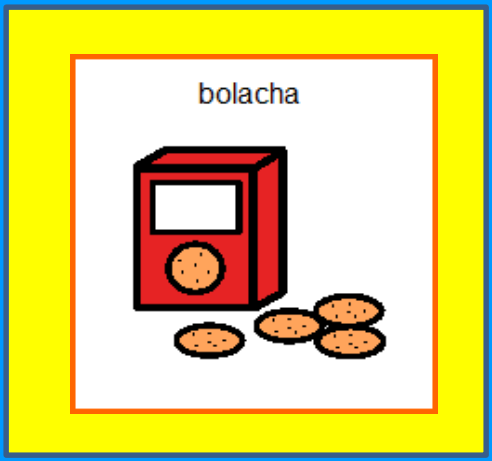

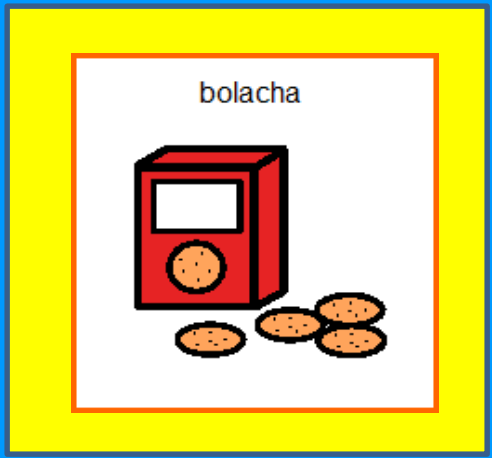

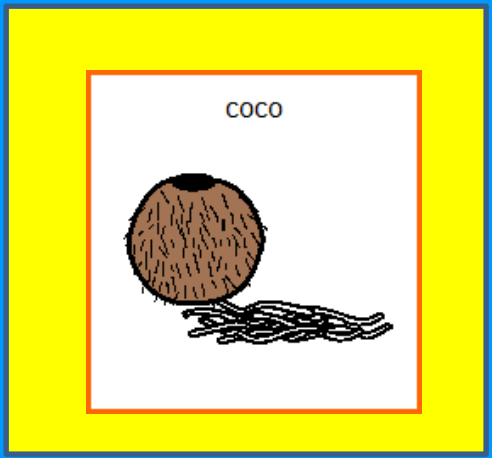

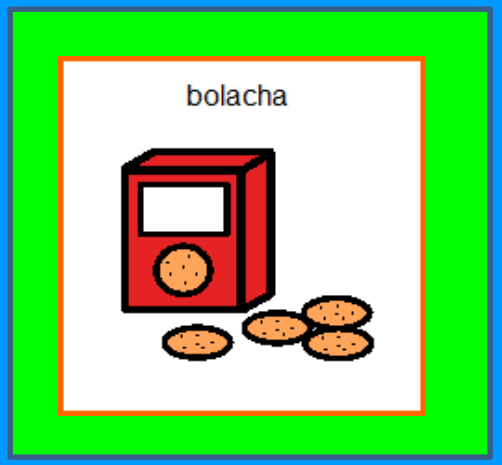

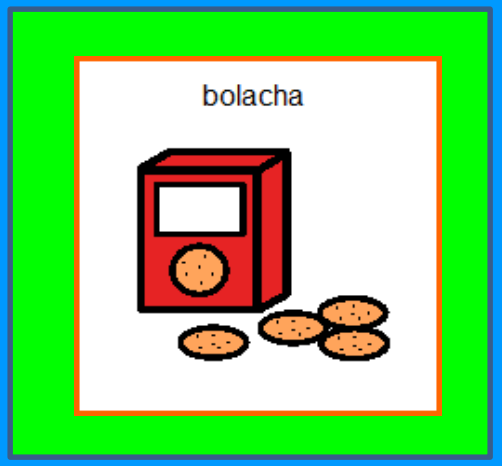

bolacha

=

bolacha

Onde está o símbolo diferente?

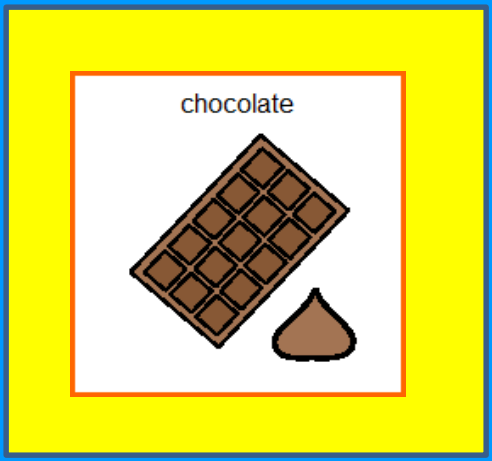

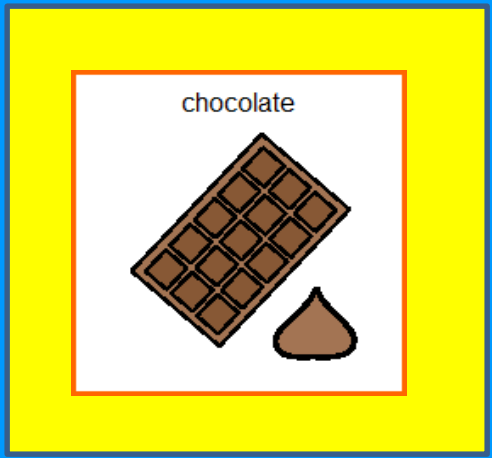

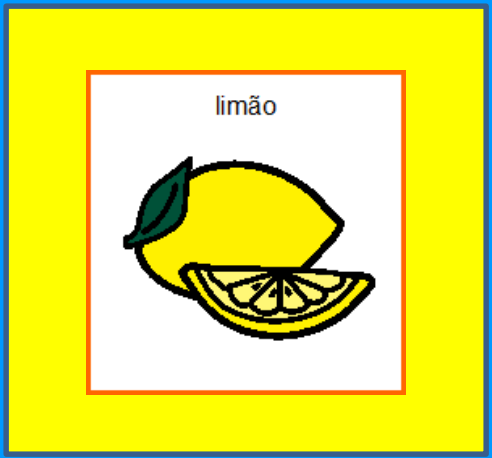

Onde está o símbolo diferente?

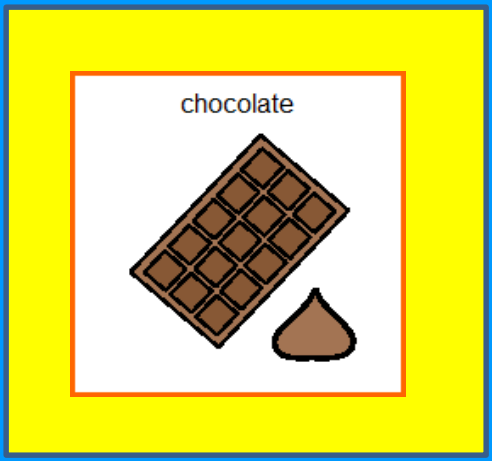

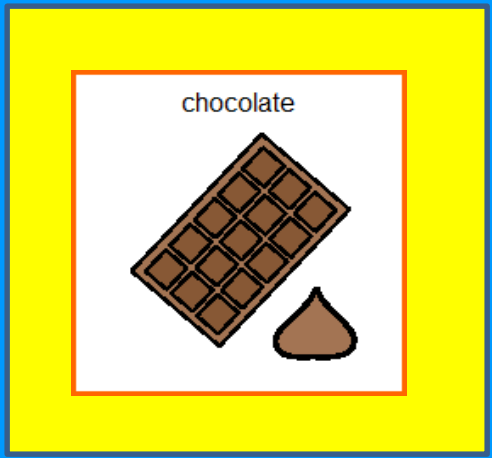

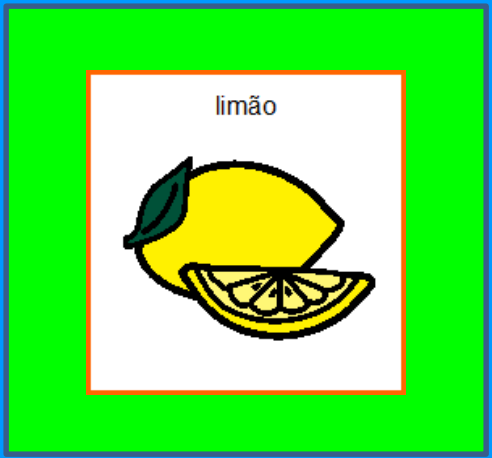

Onde está o símbolo diferente?

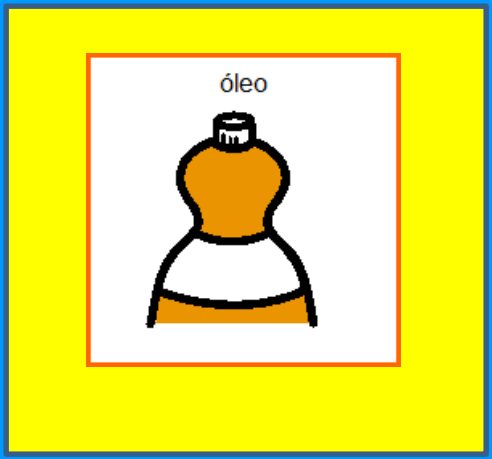

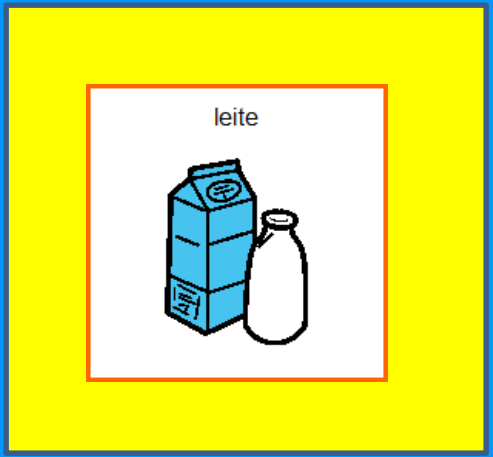

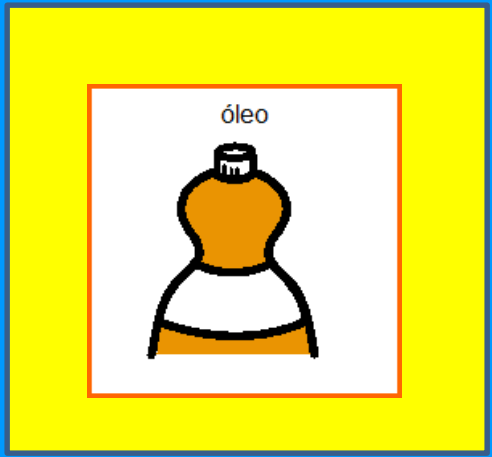

Onde está o símbolo diferente?

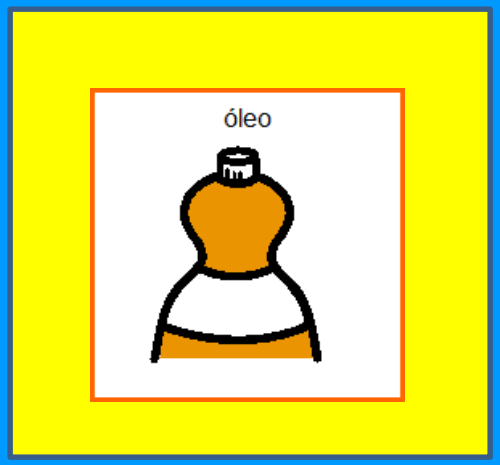

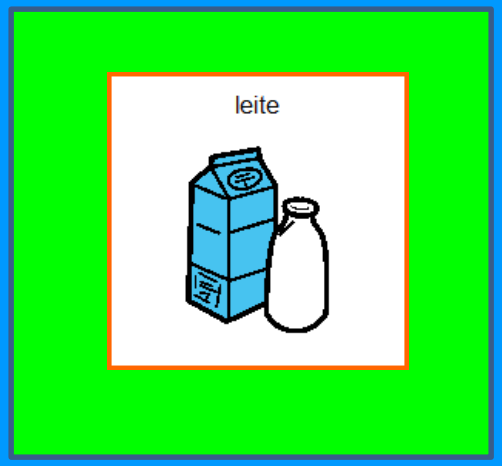

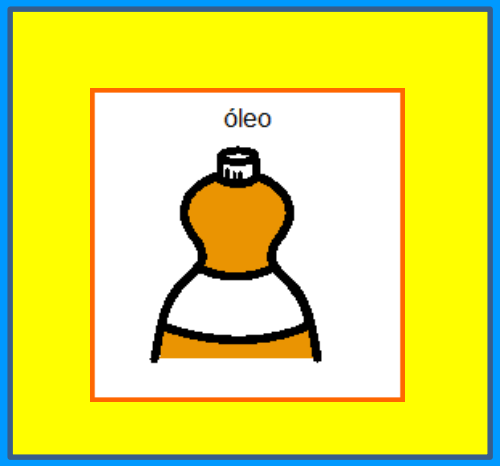

Qual é o limão maior?

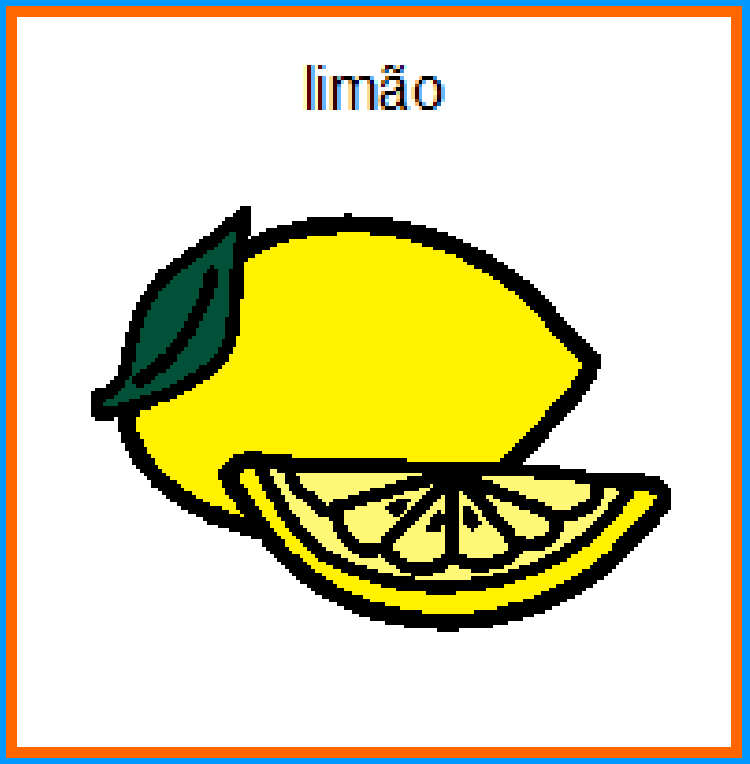

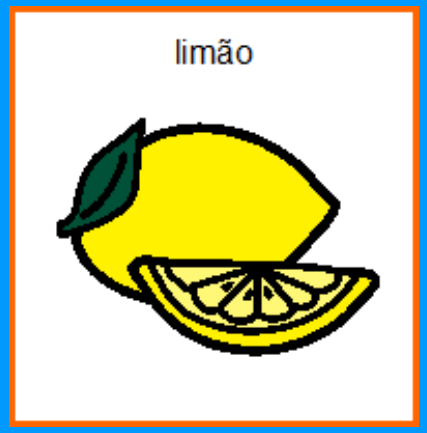

maior

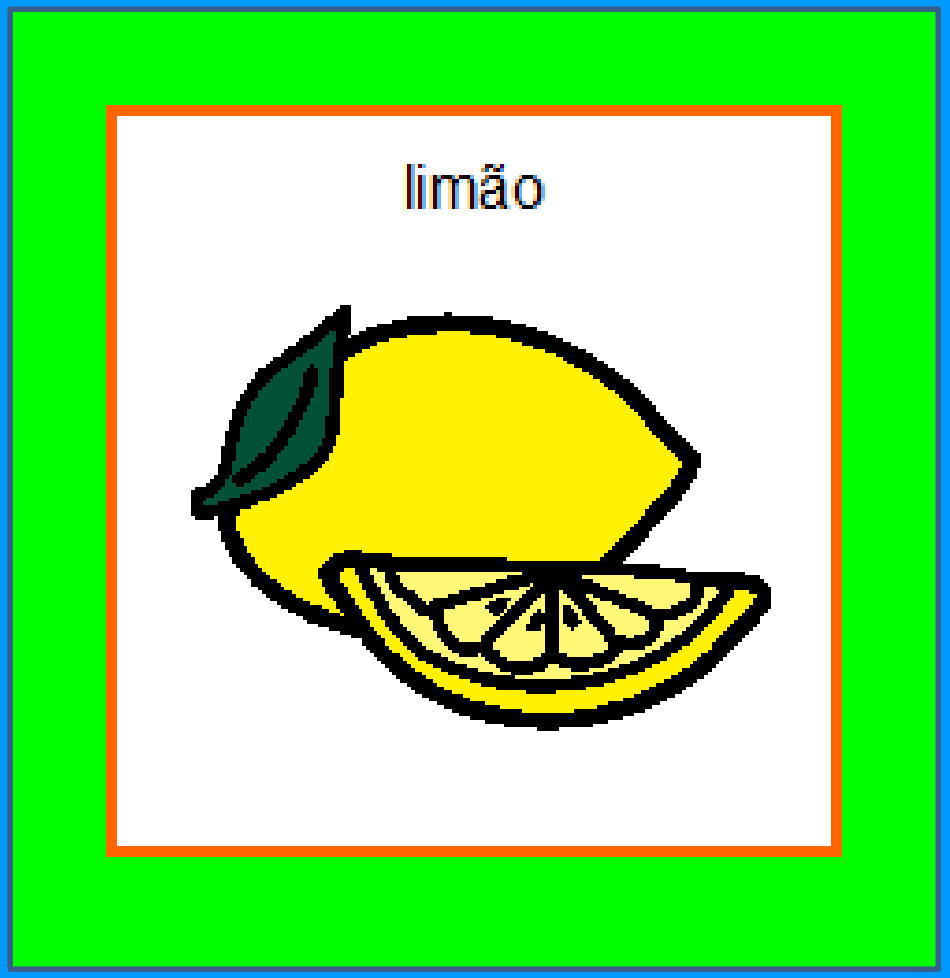

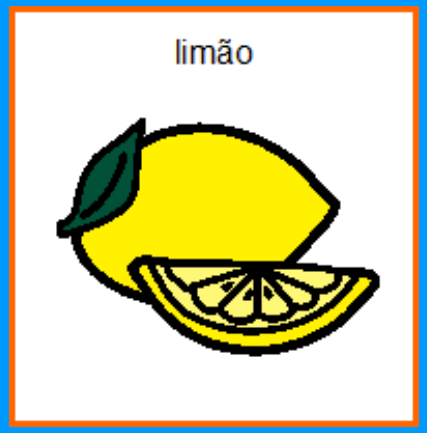

Qual é o ovo menor?

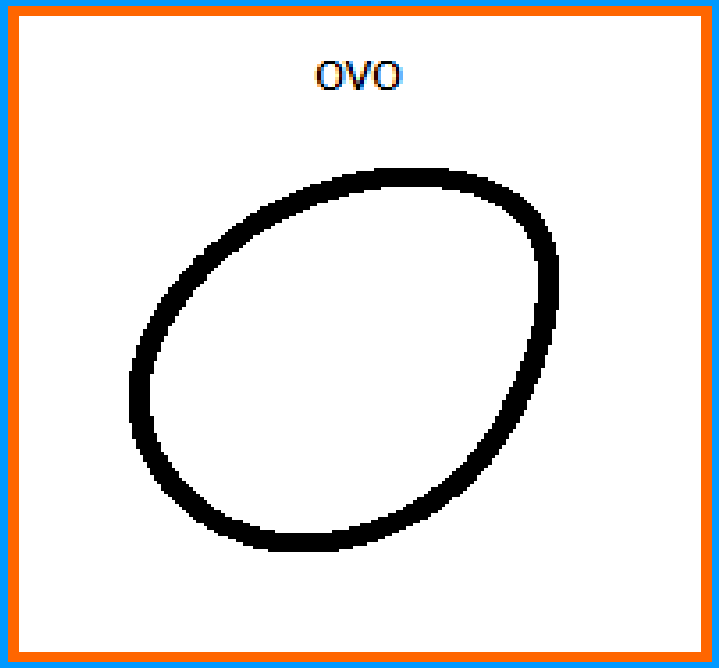

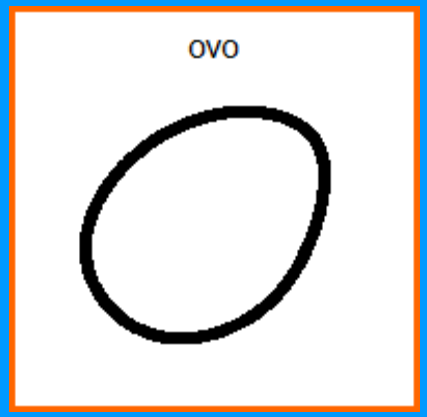

menor

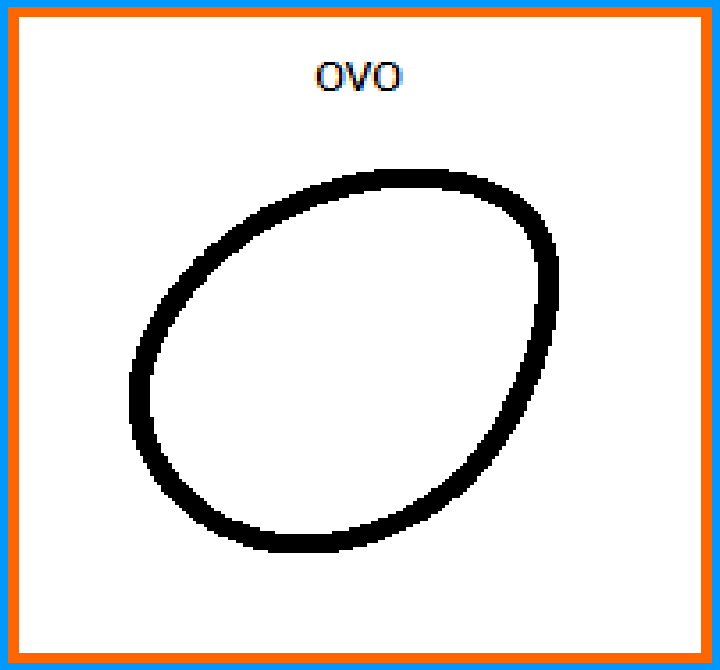

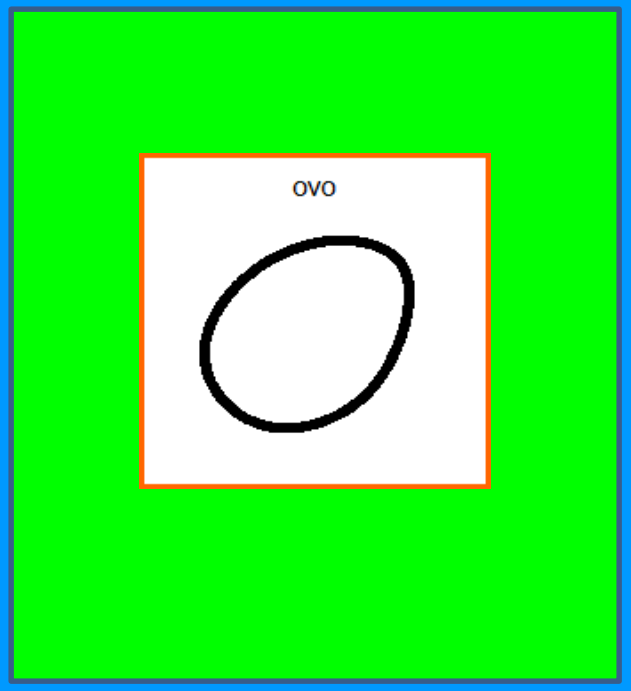

Qual é o chocolate maior?

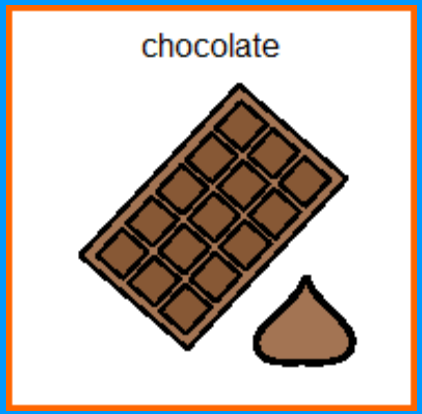

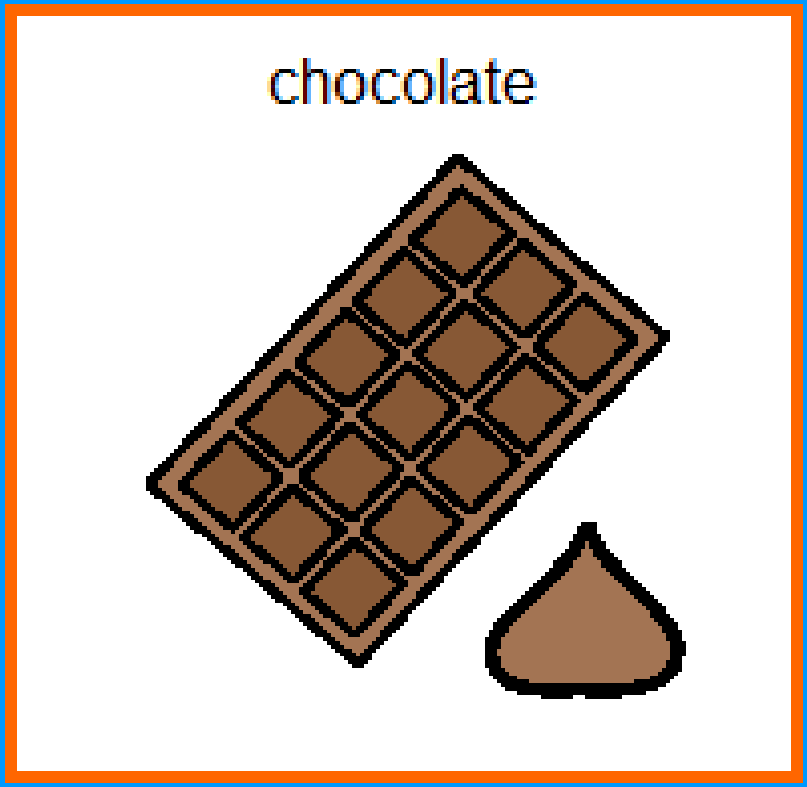

maior

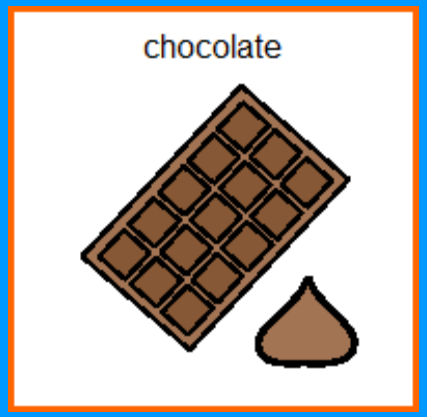

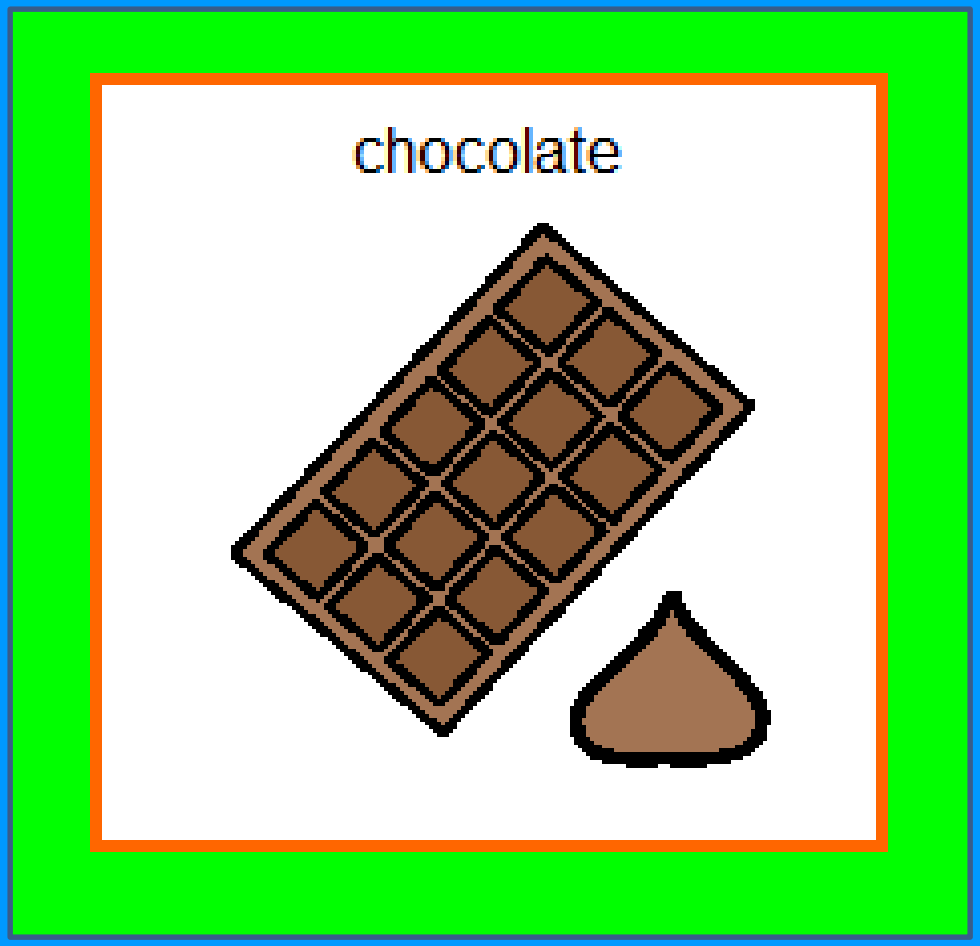

Qual é a chávena menor?

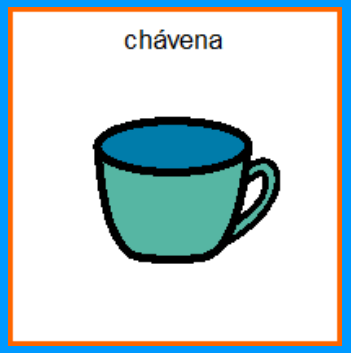

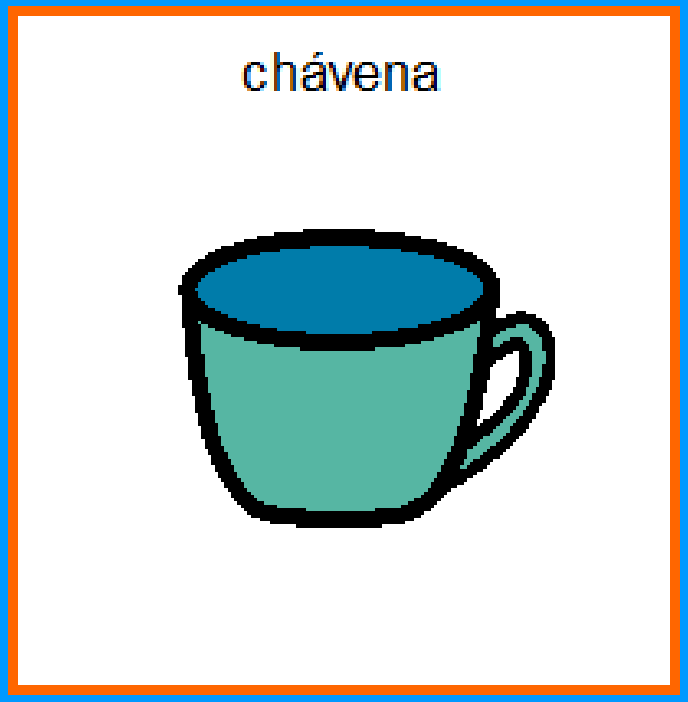

Qual é a chávena menor?

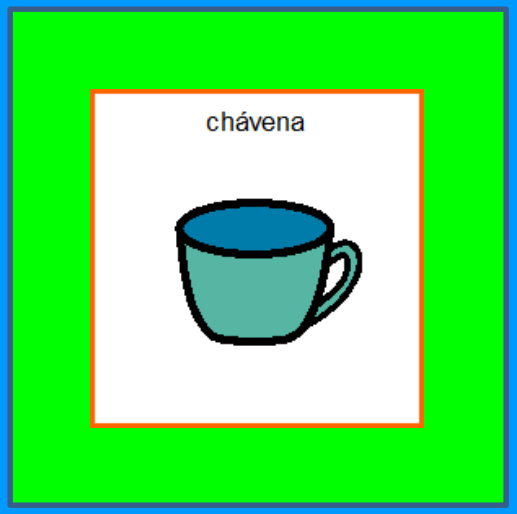

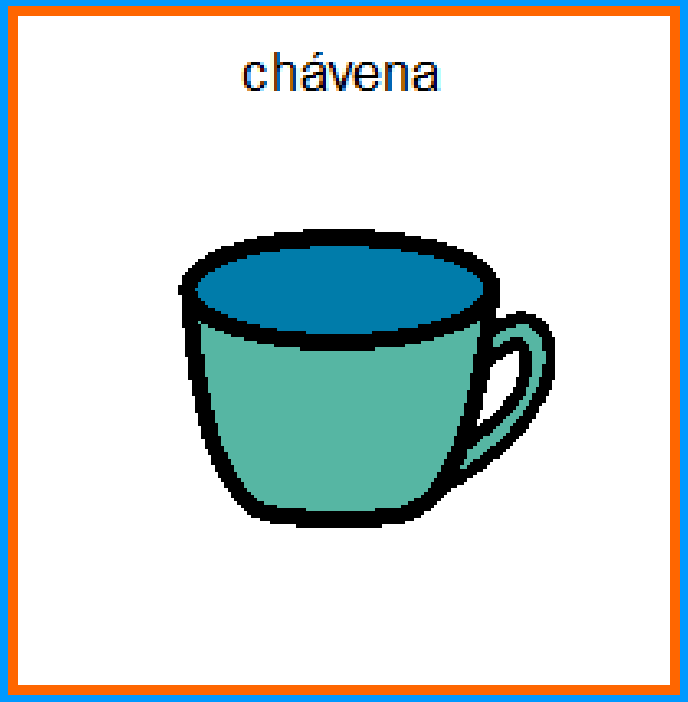